# Skip Counting by 5

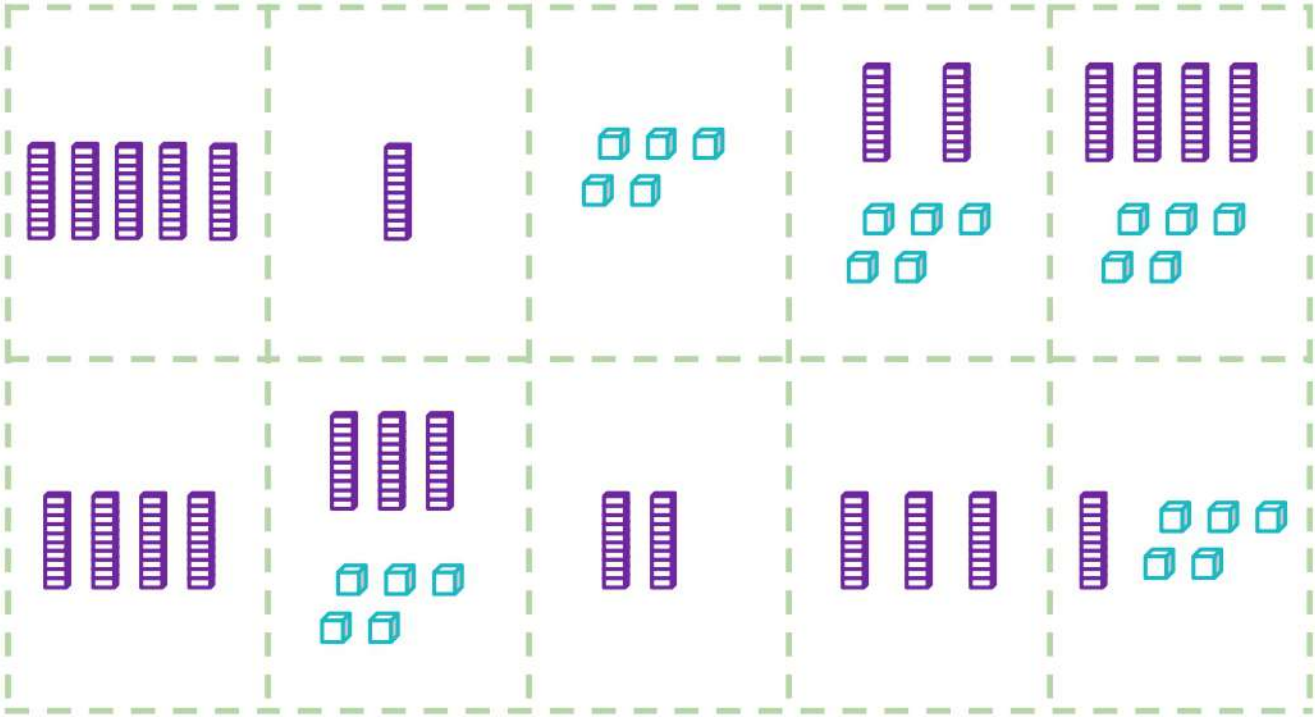

Cut and match place value blocks for the numbers

| | | | | |
|---|---|---|---|---|
| 5 | 25 | 10 | 15 | 35 |
| 45 | 50 | 40 | 30 | 20 |

Copyright © 2021 www.kikkibikki.com

# Skip Counting by 5

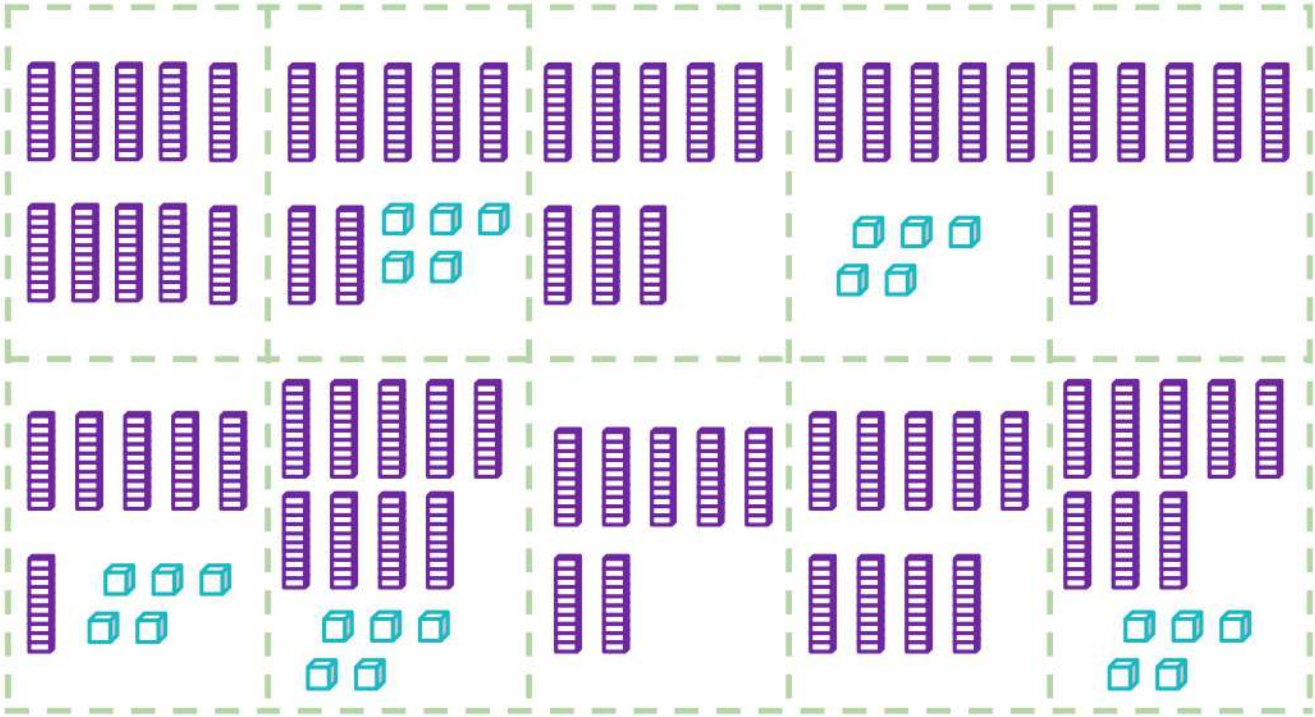

Cut and match place value blocks for the numbers

| | | | | |
|---|---|---|---|---|
| 55 | 85 | 90 | 65 | 95 |
| 75 | 70 | 80 | 100 | 60 |

Copyright © 2021 www.kikkibikki.com

# Skip Counting by 5

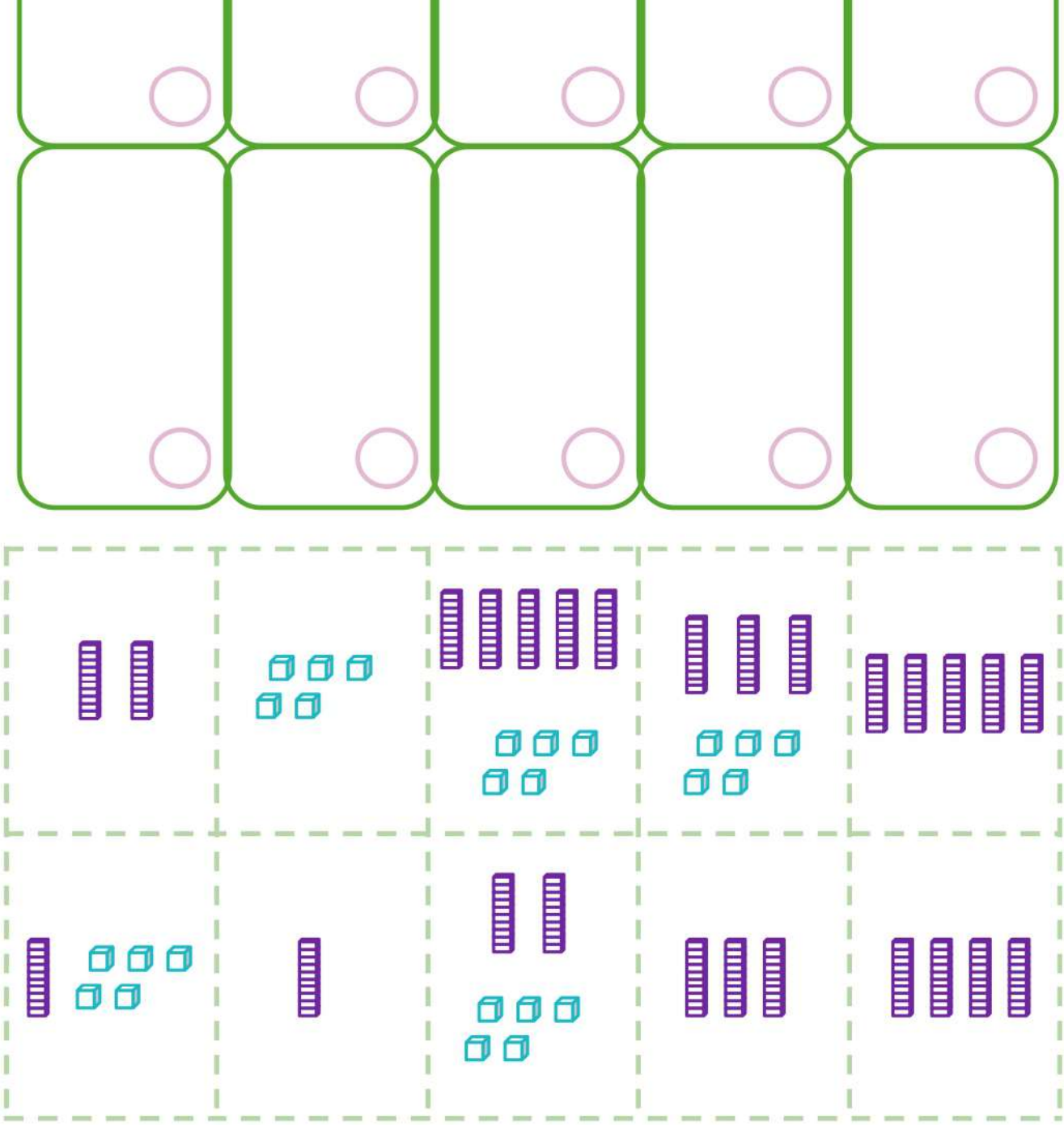

Count the pictures and paste in sequence.
Skip count by 5 to write the numbers

Copyright © 2021 www.kikkibikki.com

# Skip Counting by 5

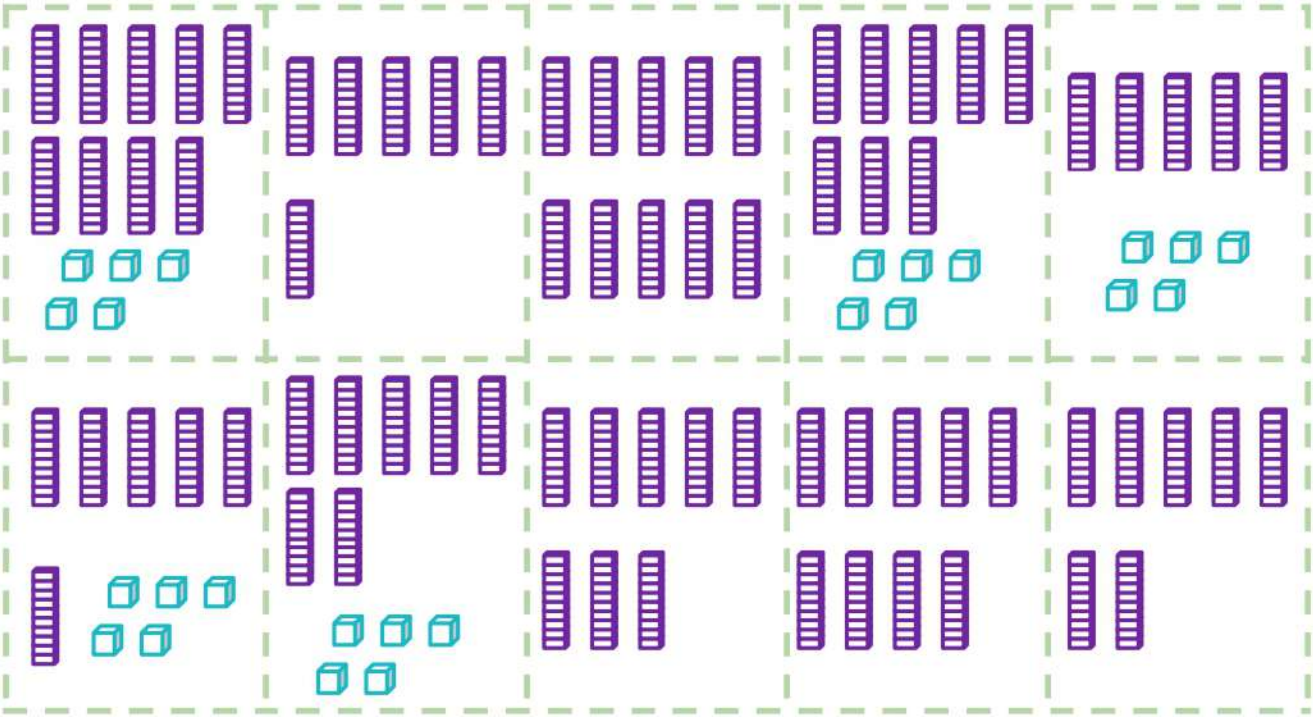

Count the pictures and paste in sequence.
Skip count by 5 to write the numbers

| | | | | |
|---|---|---|---|---|
| 55 | 75 | 80 | 70 | 90 |
| 95 | 65 | 60 | 85 | 100 |

Copyright © 2021 www.kikkibikki.com

# Skip Counting by 5

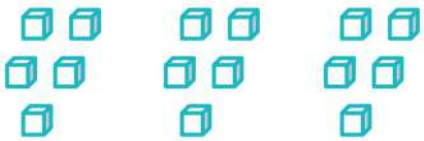

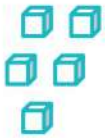

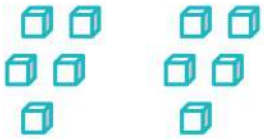

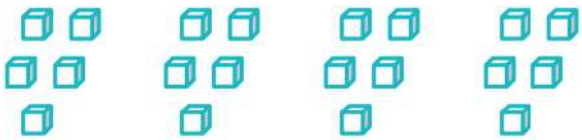

Count the blocks by 5 and write the numbers

Copyright © 2021 www.kikkibikki.com

# Skip Counting by 5

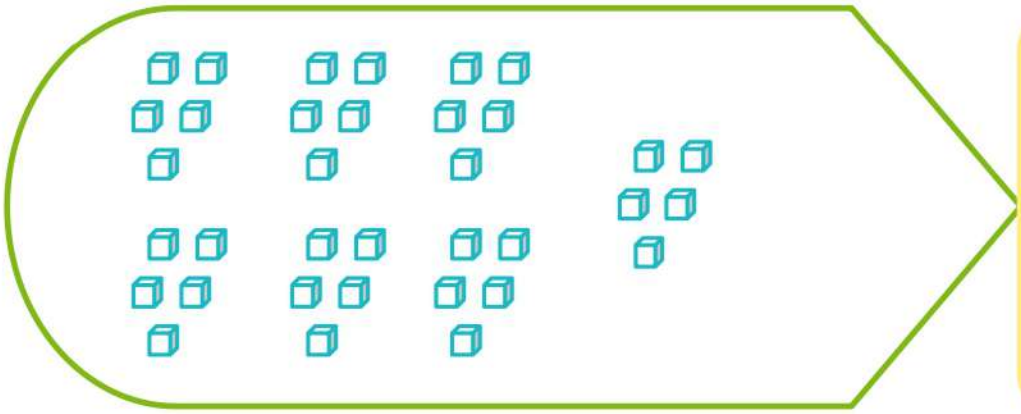

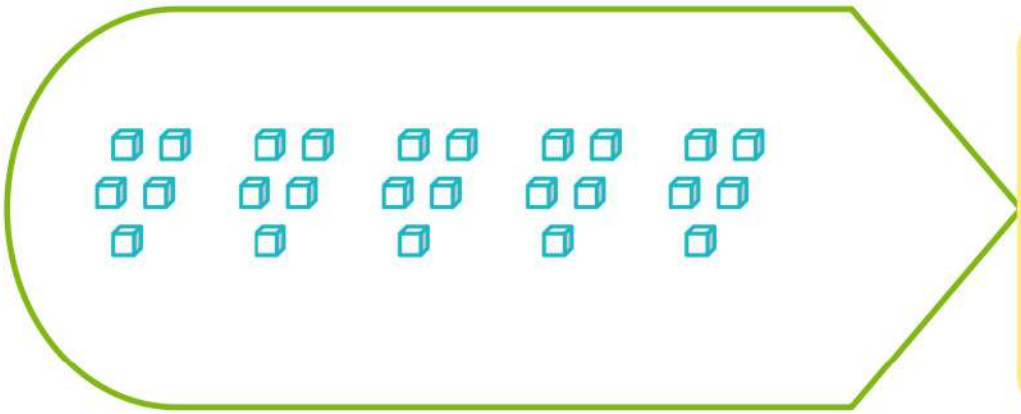

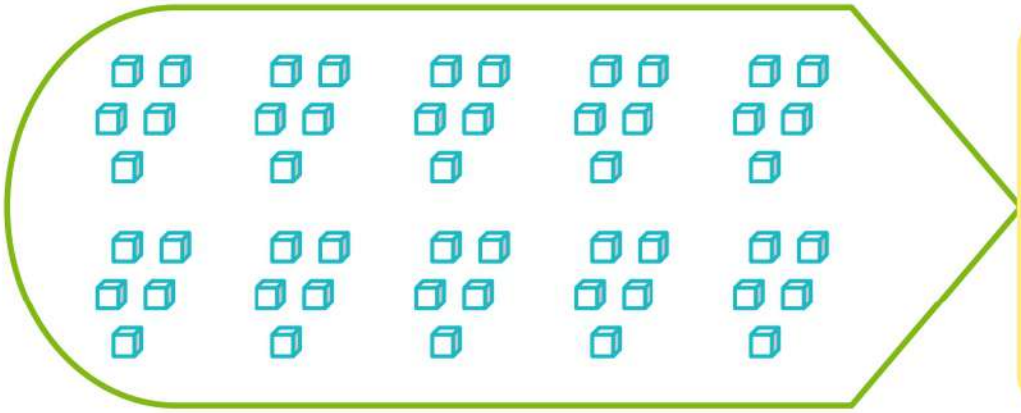

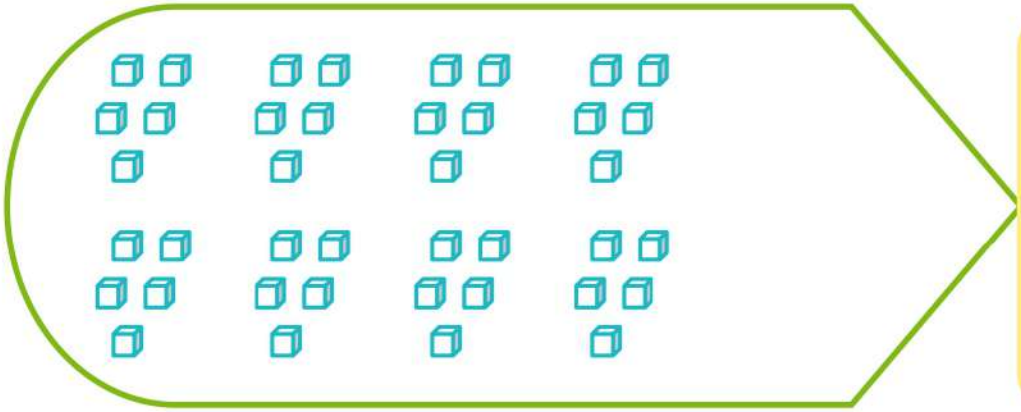

Count the blocks by 5 and write the numbers

Copyright © 2021 www.kikkibikki.com

# Skip Counting by 5

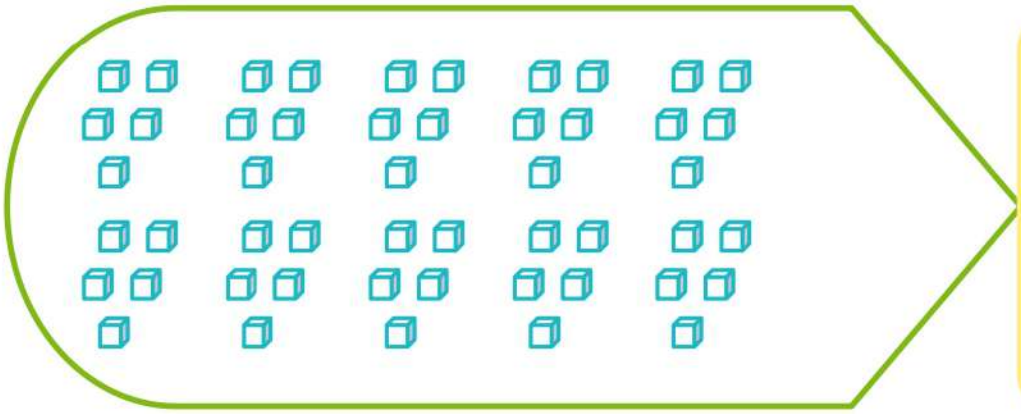

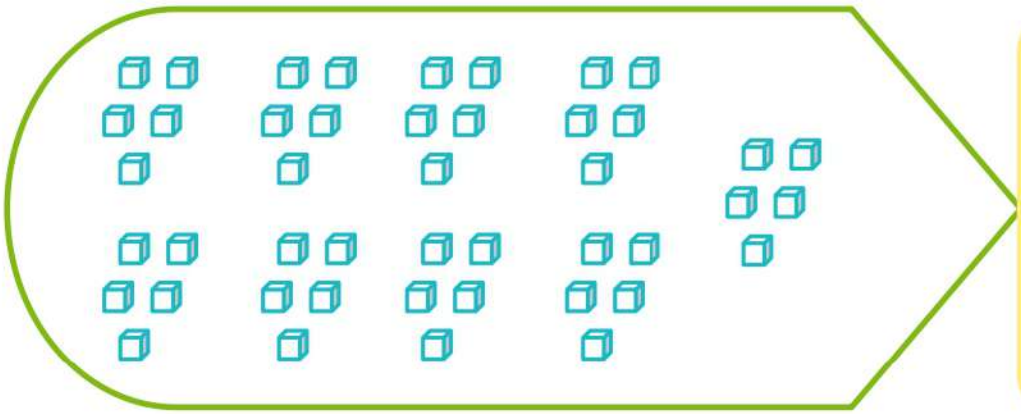

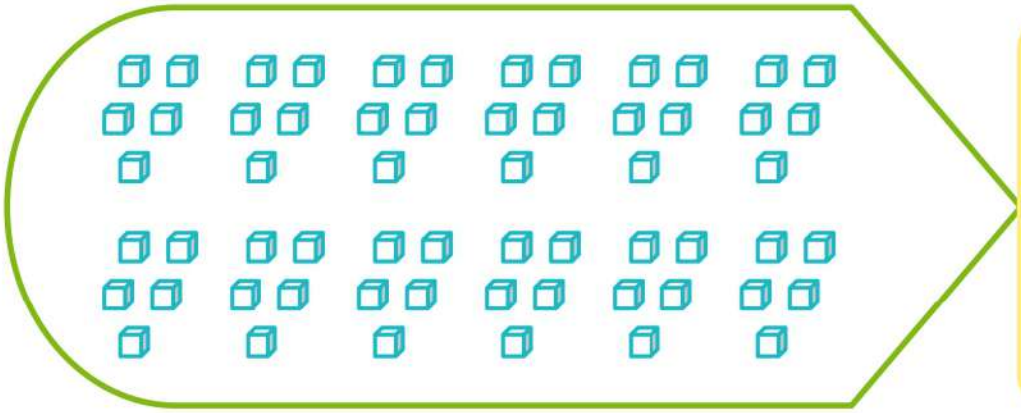

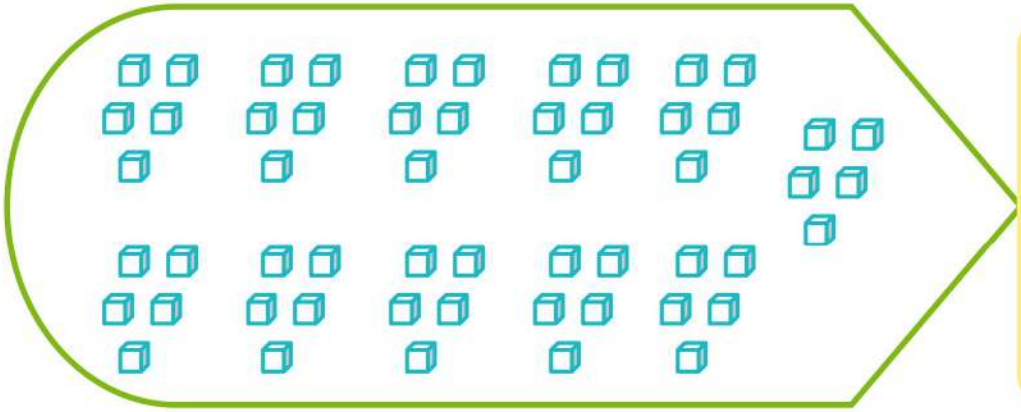

Count the blocks by 5 and write the numbers

Copyright © 2021 www.kikkibikki.com

# Skip Counting by 5

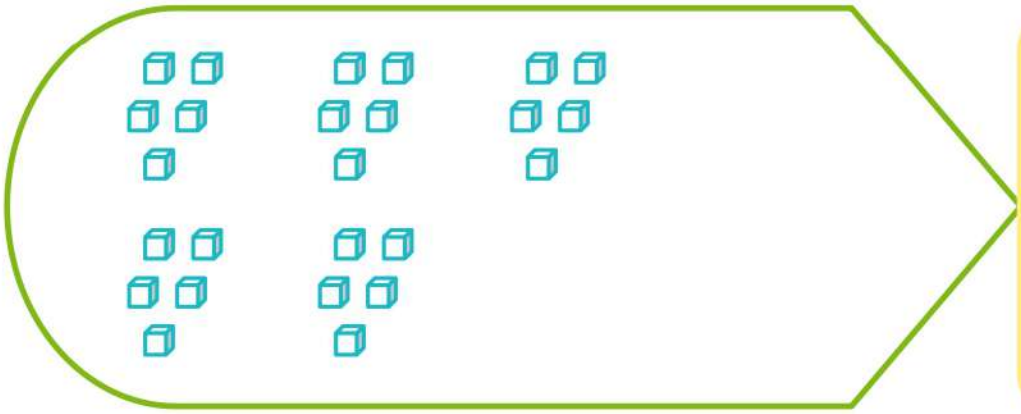

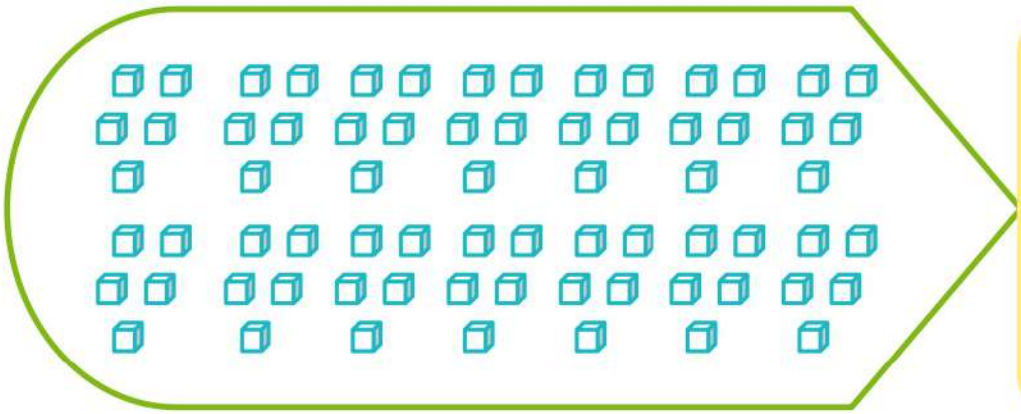

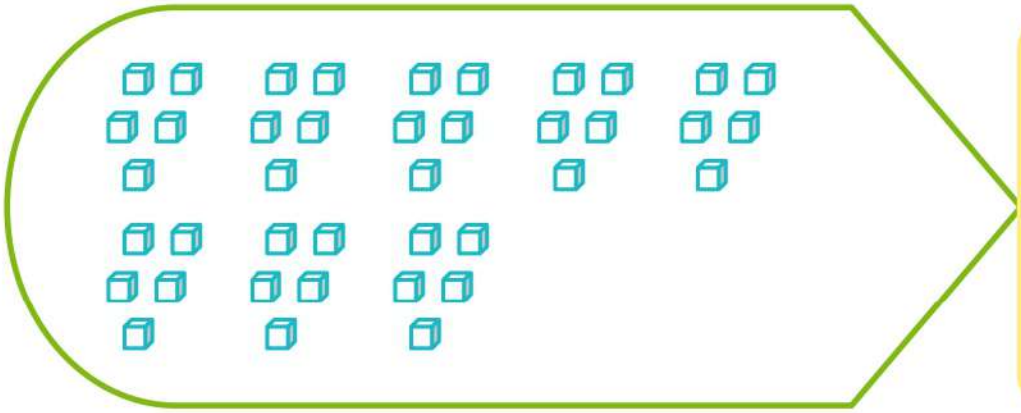

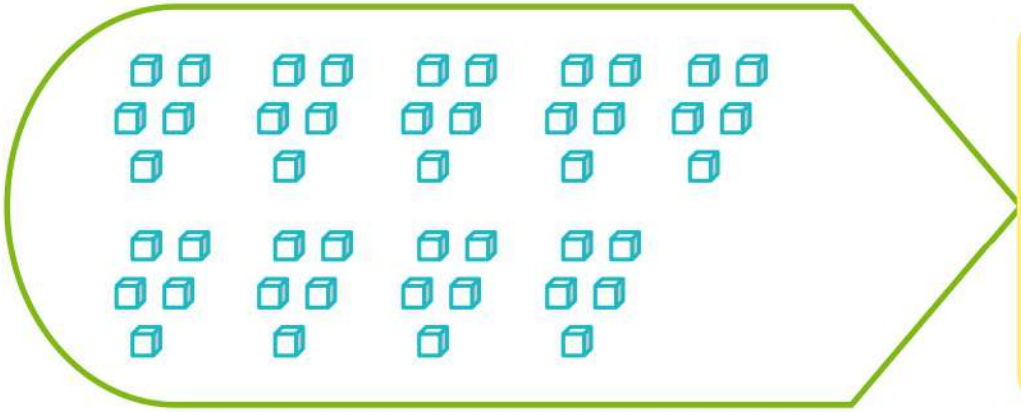

Count the blocks by 5 and write the numbers

Copyright © 2021 www.kikkibikki.com

# Skip Counting by 5

Skip count the pictures by 5 and circle the answer

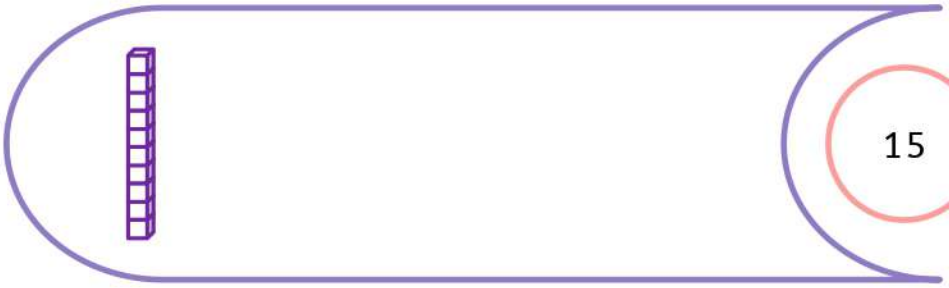

15 10 45

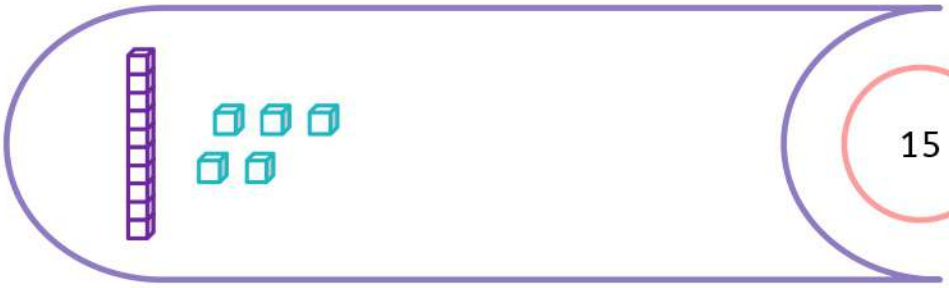

15 35 25

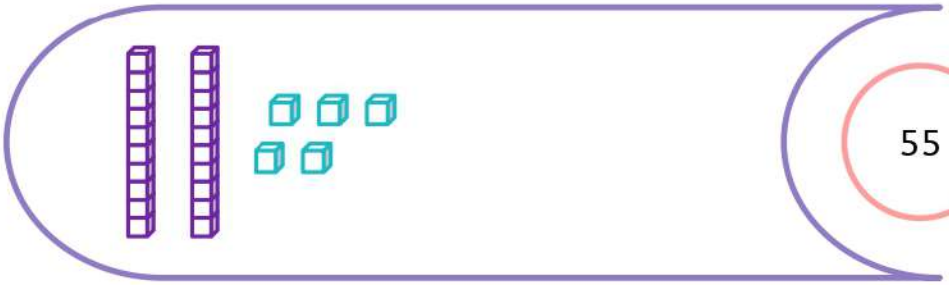

55 5 25

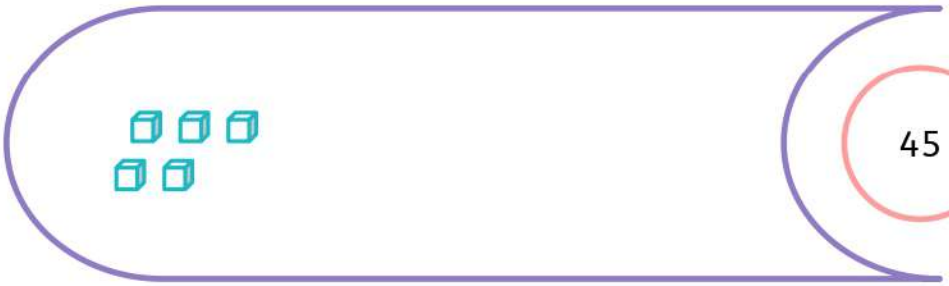

45 35 5

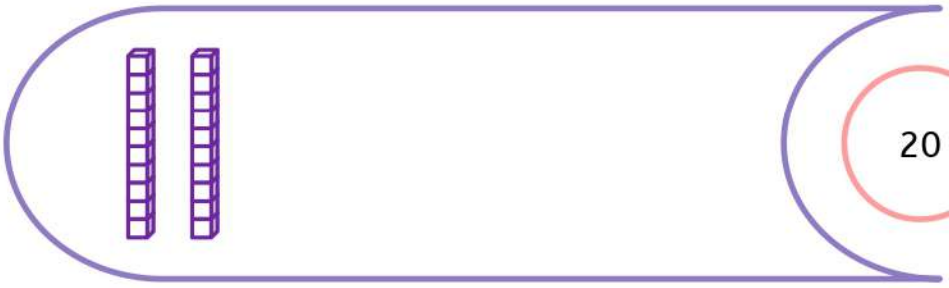

20 30 40

Copyright © 2021 www.kikkibikki.com

# Skip Counting by 5

Skip count the pictures by 5 and circle the answer

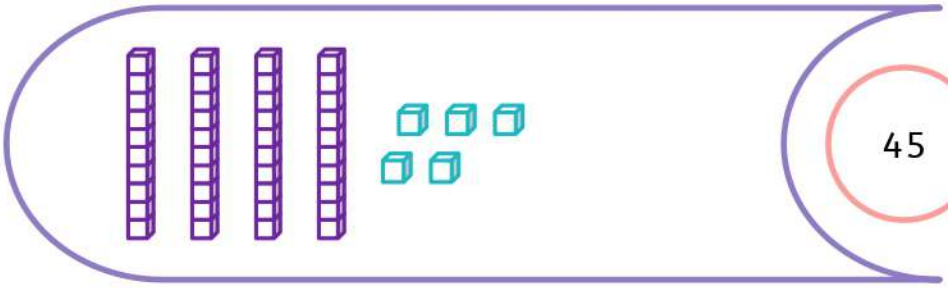

45 10 40

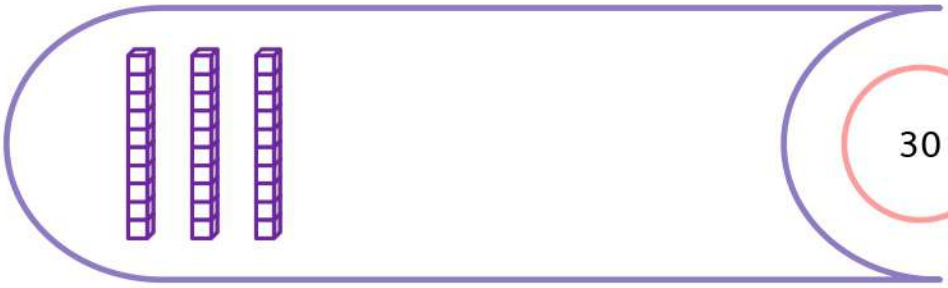

30 65 10

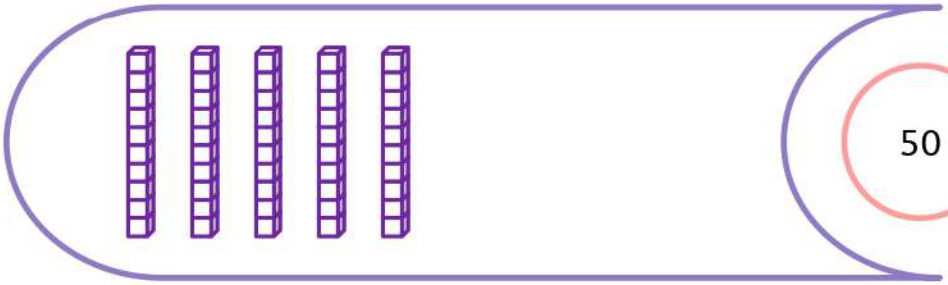

50 80 60

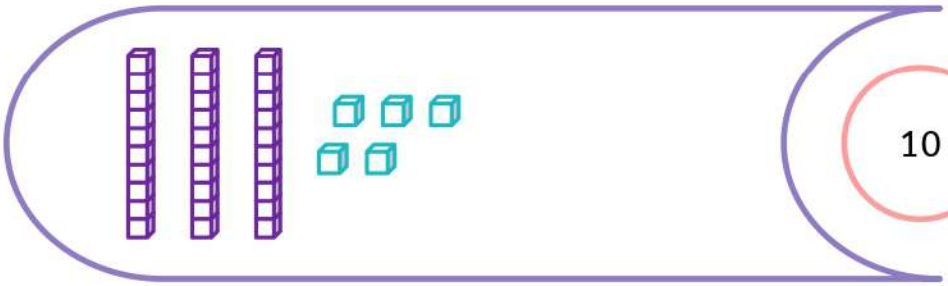

10 30 35

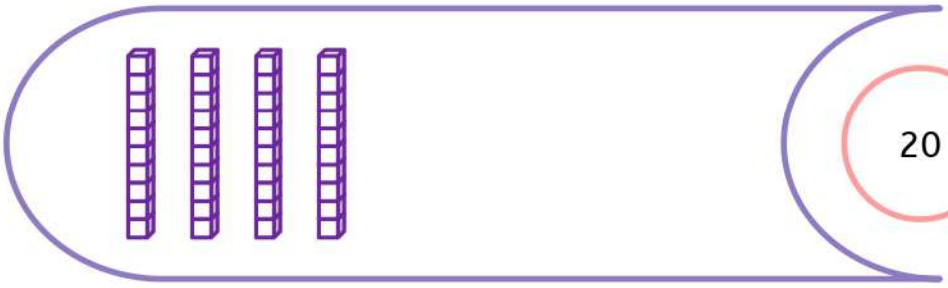

20 60 40

Copyright © 2021 www.kikkibikki.com

# Skip Counting by 5

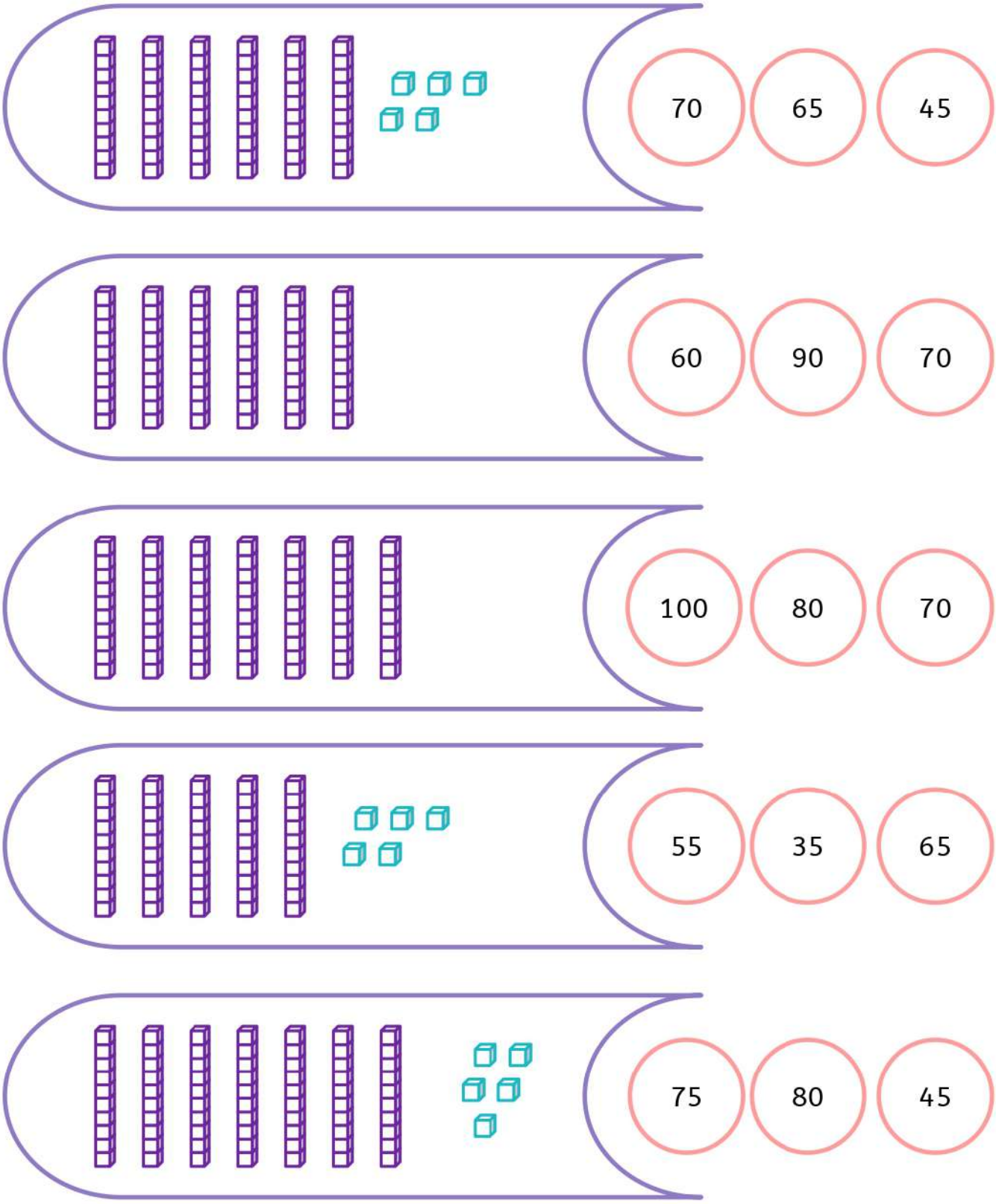

Skip count the pictures by 5 and circle the answer

Copyright © 2021 www.kikkibikki.com

# Skip Counting by 5

Skip count the pictures by 5 and circle the answer

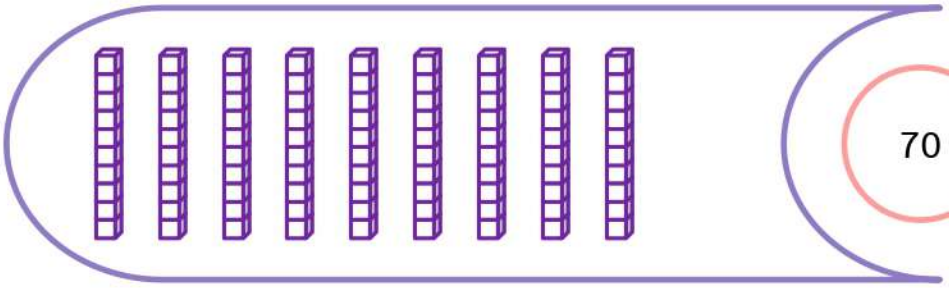

70 90 40

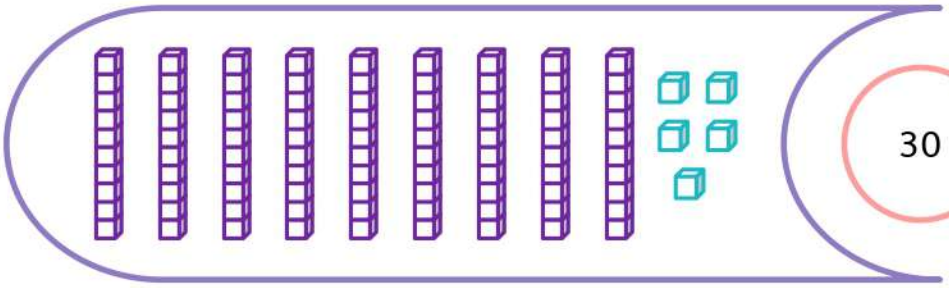

30 95 70

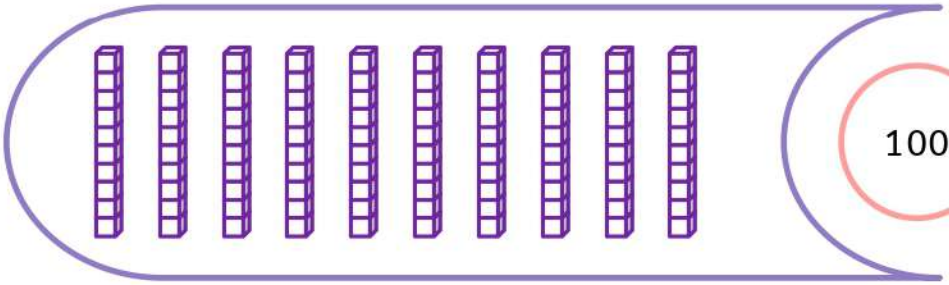

100 80 60

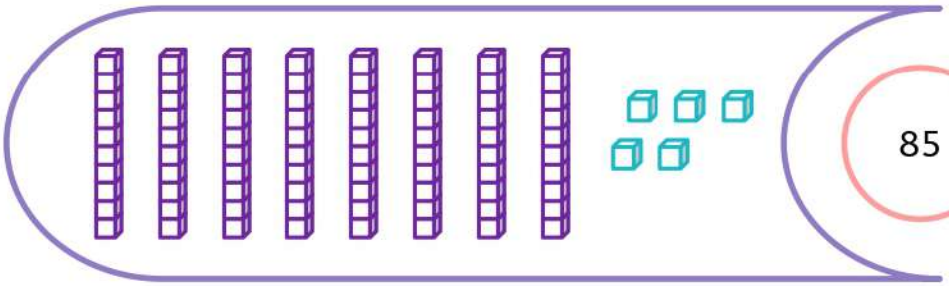

85 35 60

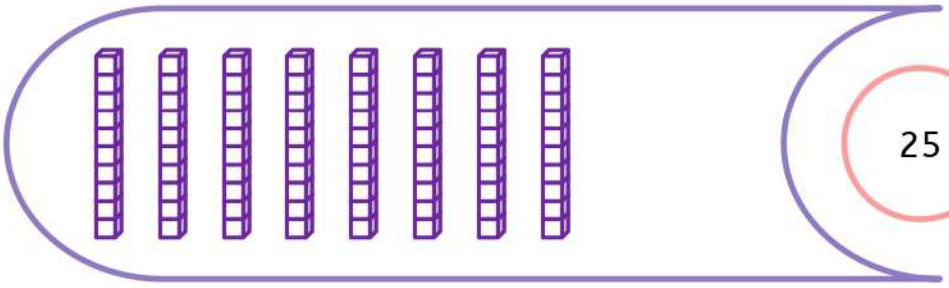

25 80 40

Copyright © 2021 www.kikkibikki.com

# Skip Counting by 5

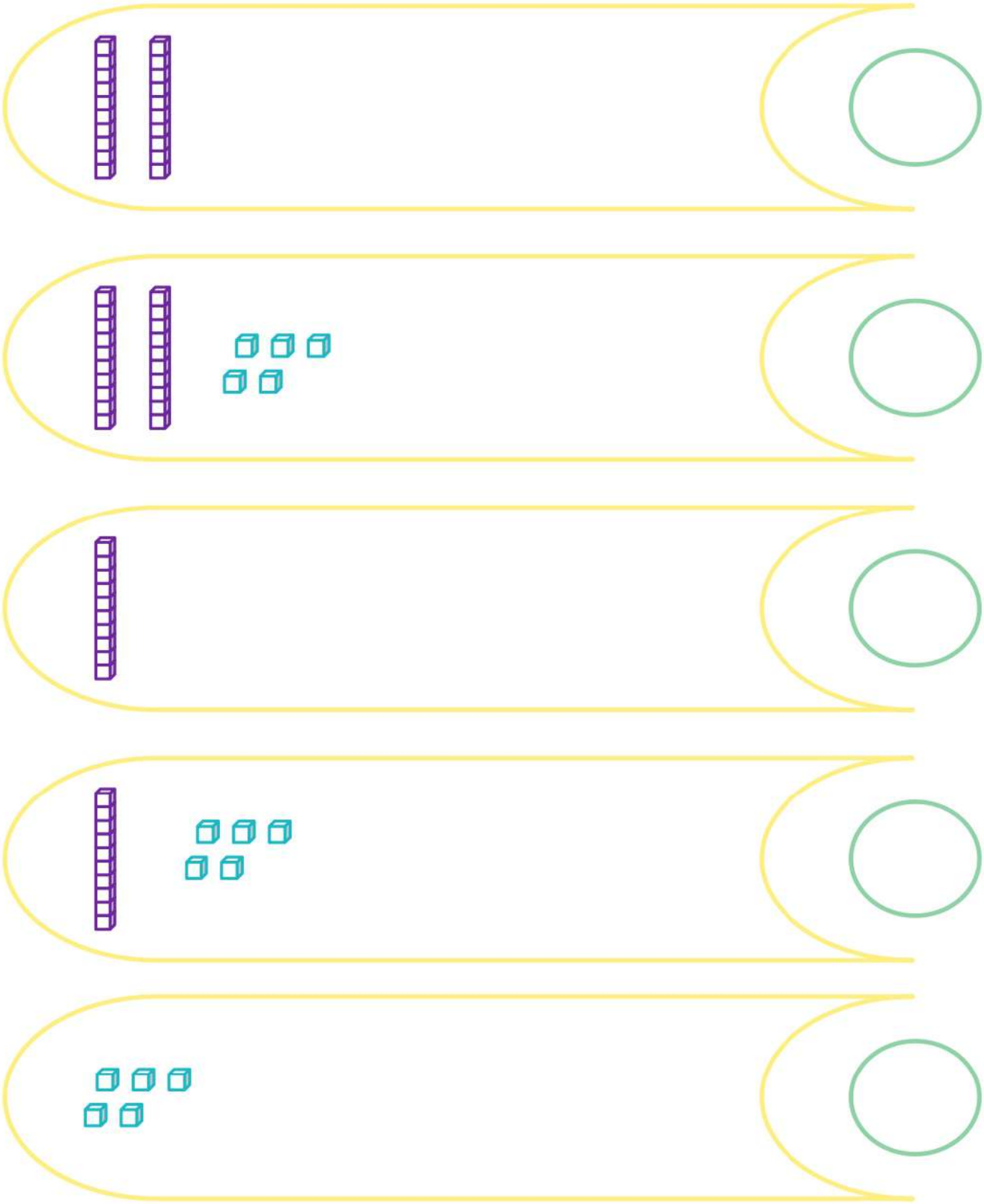

Skip count the pictures by 5 and write the answer

Copyright © 2021 www.kikkibikki.com

# Skip Counting by 5

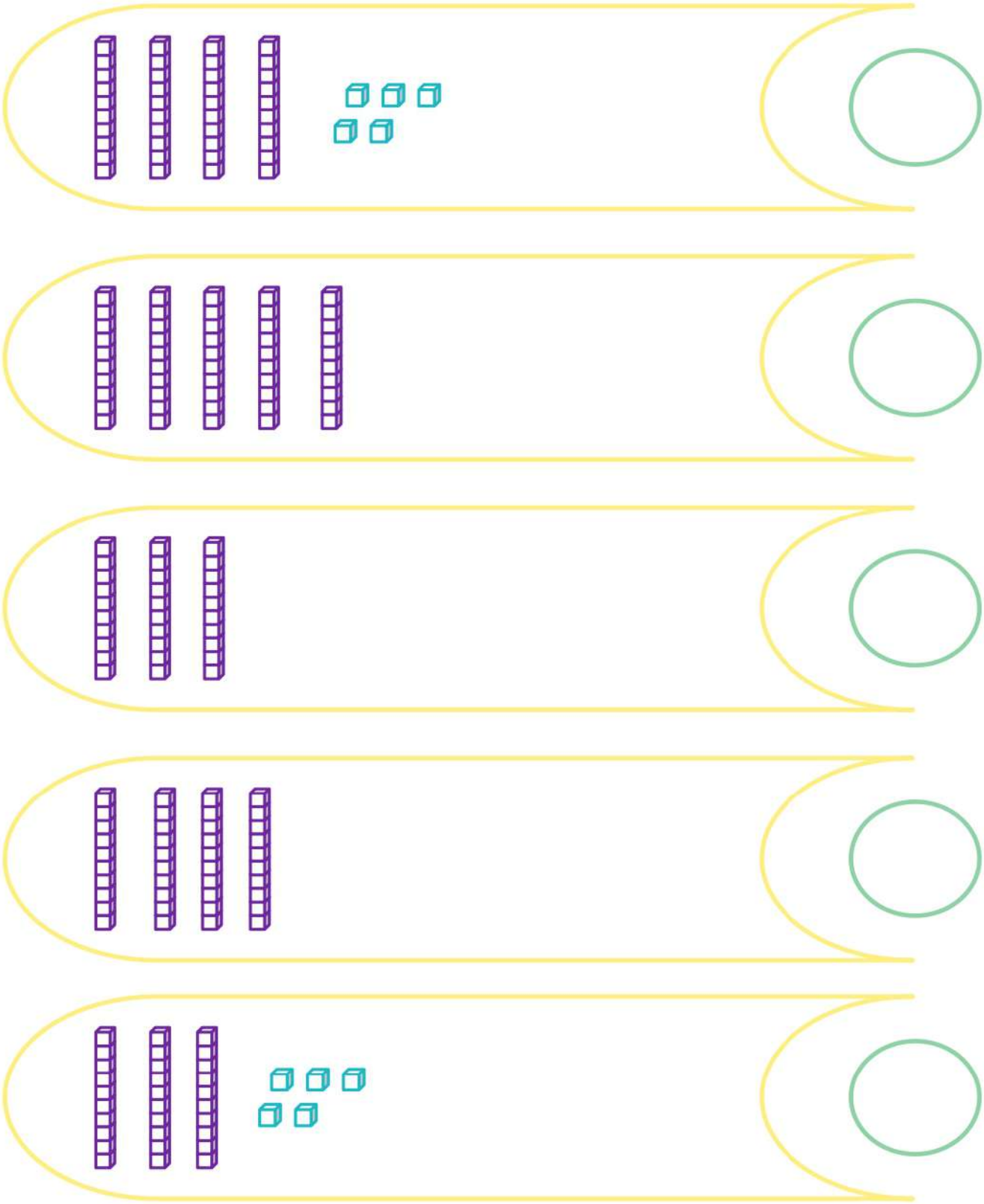

Skip count the pictures by 5 and write the answer

Copyright © 2021 www.kikkibikki.com

# Skip Counting by 5

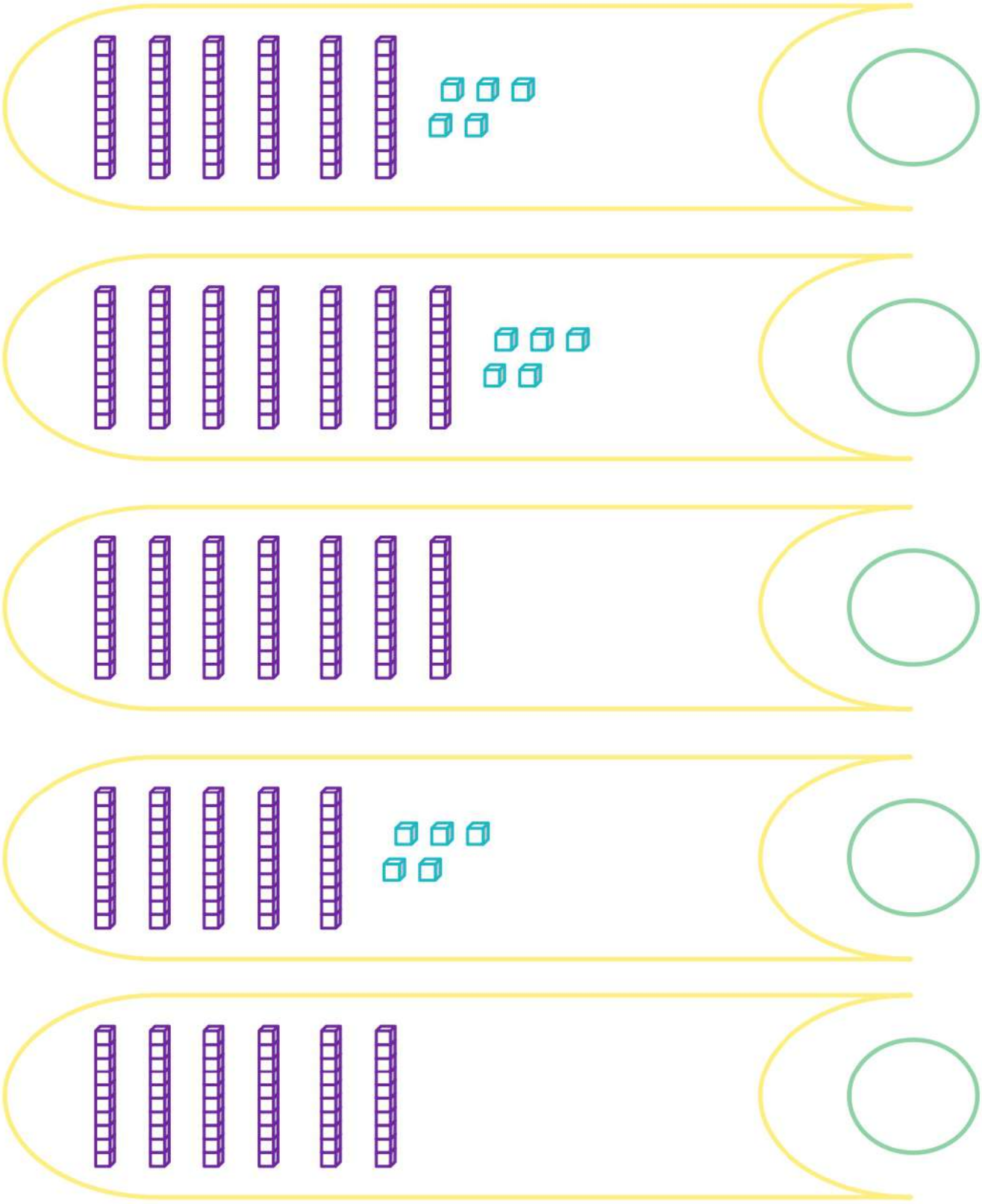

Skip count the pictures by 5 and write the answer

Copyright © 2021 www.kikkibikki.com

# Skip Counting by 5

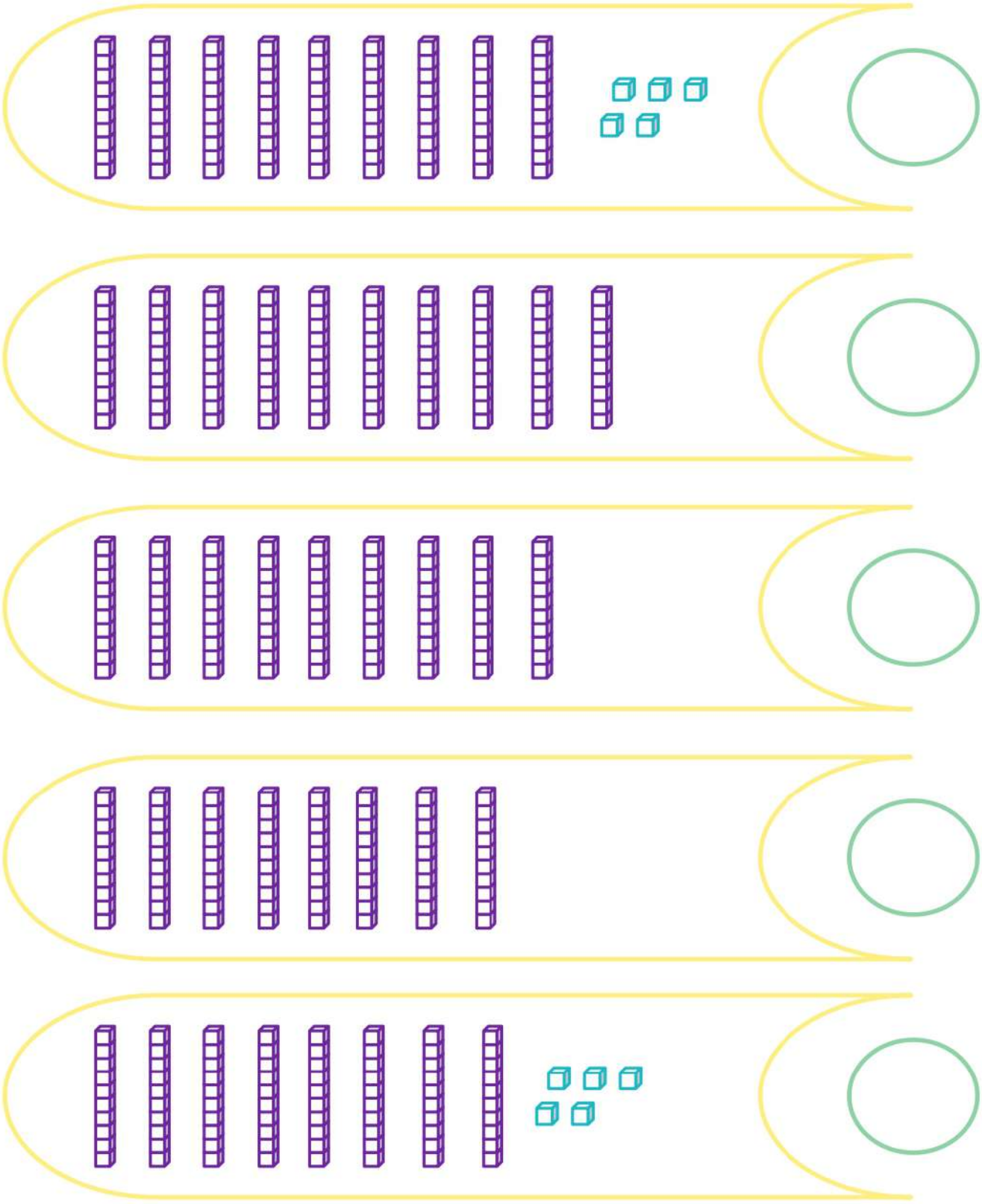

Skip count the pictures by 5 and write the answer

Copyright © 2021 www.kikkibikki.com

# Skip Counting by 5

Write the missing numbers to complete the sequence

| | | | | | |
|---|---|---|---|---|---|
| 10 | 15 | 20 | 25 | 30 | 35 |
| 50 | 55 | 60 | 65 | 75 | 80 |
| 25 | 30 | 35 | 40 | 45 | 50 |
| 40 | 45 | 50 | 55 | 60 | 65 |
| 35 | 40 | 45 | 50 | 55 | 60 |

Copyright © 2021 www.kikkibikki.com

# Skip Counting by 5

Write the missing numbers to complete the sequence

| | | | | | |
|---|---|---|---|---|---|
| 15 | 20 | 30 | 35 | 50 | 55 |
| 75 | 80 | 85 | 90 | 95 | 100 |
| 35 | 40 | 45 | 50 | 55 | 60 |
| 55 | 60 | 65 | 70 | 75 | 80 |
| 30 | 35 | 40 | 45 | 50 | 55 |

Copyright © 2021 www.kikkibikki.com

# Skip Counting by 5

Write the missing numbers to complete the sequence

| | | | | | |
|---|---|---|---|---|---|
| 10 | 15 | 20 | 25 | | 35 |
| 30 | 35 | 40 | | 50 | |
| 20 | 25 | 30 | | | |
| 40 | 45 | 50 | 55 | | |
| 50 | 55 | 60 | | 70 | |
| 75 | 80 | | | 95 | |
| 40 | 45 | 50 | | | 65 |

Copyright © 2021 www.kikkibikki.com

# Skip Counting by 10

Write before and after numbers to complete the number sequence

| | | | | | |
|---|---|---|---|---|---|
| 10 | | 20 | 25 | | 35 |
| 40 | 45 | | | 60 | 65 |
| 70 | 75 | | 85 | 90 | |
| 40 | 45 | 50 | | | |
| 50 | 55 | | | 70 | |
| 75 | 80 | 85 | | 95 | |
| 30 | 45 | 50 | | | |

Copyright © 2021 www.kikkibikki.com