Compare and Find

Choose the correct answer from the options.
Write the number.

6 <

8	16	5	12	10	15

12 >

8	18	20	14	18	20

25 <

30	15	28	38	17	21

42 <

34	18	41	55	33	40

Copyright © 2021 www.kikkibikki.com

Compare and Find

Choose the correct answer from the options.
Write the number.

55 <

8	16	56	86	10	15

77 <

10	50	11	3	57	87

49 >

2	17	55	24	13	59

38 >

19	24	13	63	47	4

Copyright © 2021 www.kikkibikki.com

Compare and Find

Choose the correct answer from the options.
Write the number.

68 <

8	16	56	96	10	15

98 <

99	55	33	12	9	5

88 >

15	10	7	19	87	63

29 <

9	18	38	48	68	79

Copyright © 2021 www.kikkibikki.com

Compare and Find

Choose the correct answer from the options.
Write the number.

68 >

8 | 16 | 56 | 96 | 10 | 15

99 >

68 | 79 | 55 | 12 | 33 | 9

81 >

62 | 72 | 25 | 36 | 48 | 59

77 <

15 | 9 | 1 | 44 | 82 | 63

Copyright © 2021 www.kikkibikki.com

Compare and Write

Write the number in the given box.
Write the correct greater-than or lesser-than symbol

Two		one
Six		Nineteen
Thirty six		Twenty five
Forty eight		Fifty eight

Copyright © 2021 www.kikkibikki.com

Compare and Write

Write the number in the given box.
Write the correct greater-than or lesser-than symbol

Seventy five		Thirty three
Eighteen		Ten
Fifty seven		Sixty seven
Eighty		Ninety one

Copyright © 2021 www.kikkibikki.com

Compare and Write

Write the number in the given box.
Write the correct greater-than or lesser-than symbol

Forty three		Seventy two
Eighty eight		Sixty eight
Fifty		Twenty
Forty two		Twenty one

Copyright © 2021 www.kikkibikki.com

Compare and Write

Write the number in the given box.
Write the correct greater-than or lesser-than symbol

Eighty seven		Ninety five
Ninety nine		Seventy five
Thirty eight		Fifty
Fifty seven		Ninety nine

Copyright © 2021 www.kikkibikki.com

Compare and Write

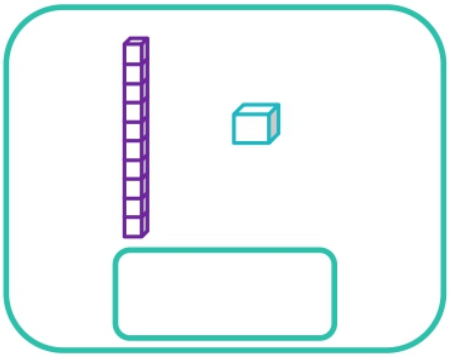

Count and write the number for the place value block.
Compare and circle the correct greater-than or lesser-than keyword and write the symbol

Greater Than

Lesser Than

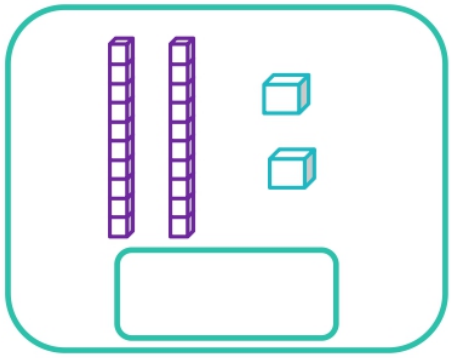

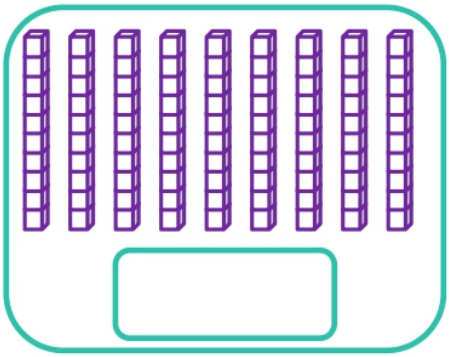

Greater Than

Lesser Than

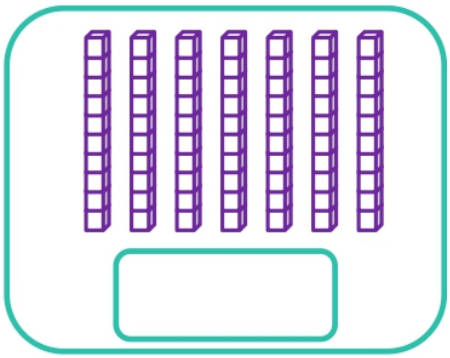

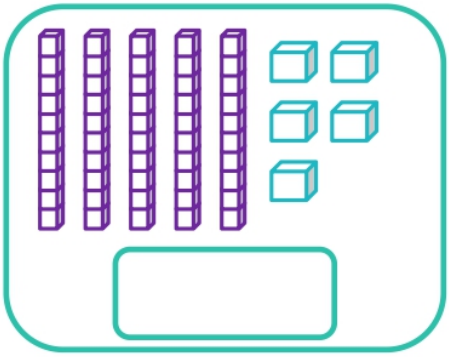

Greater Than

Lesser Than

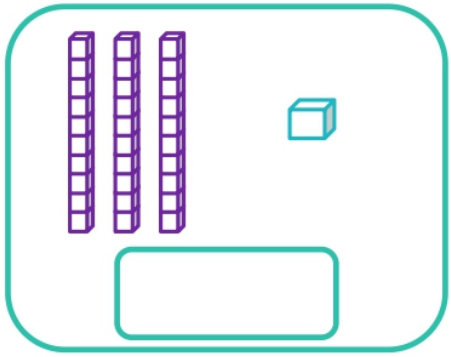

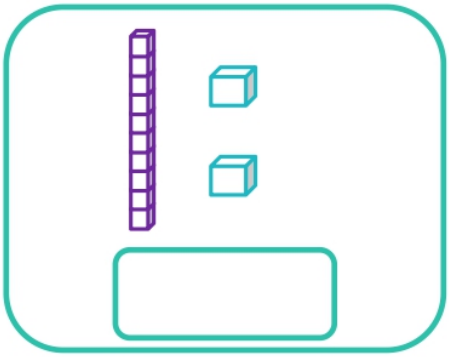

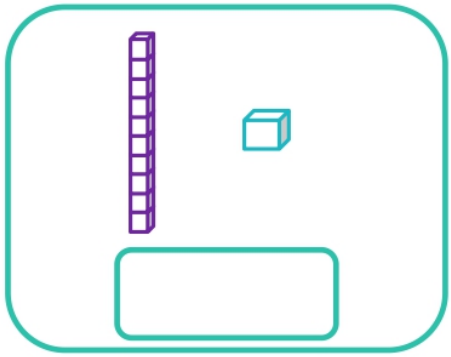

Greater Than

Lesser Than

Copyright © 2021 www.kikkibikki.com

Compare and Write

Count and write the number for the place value blocks.

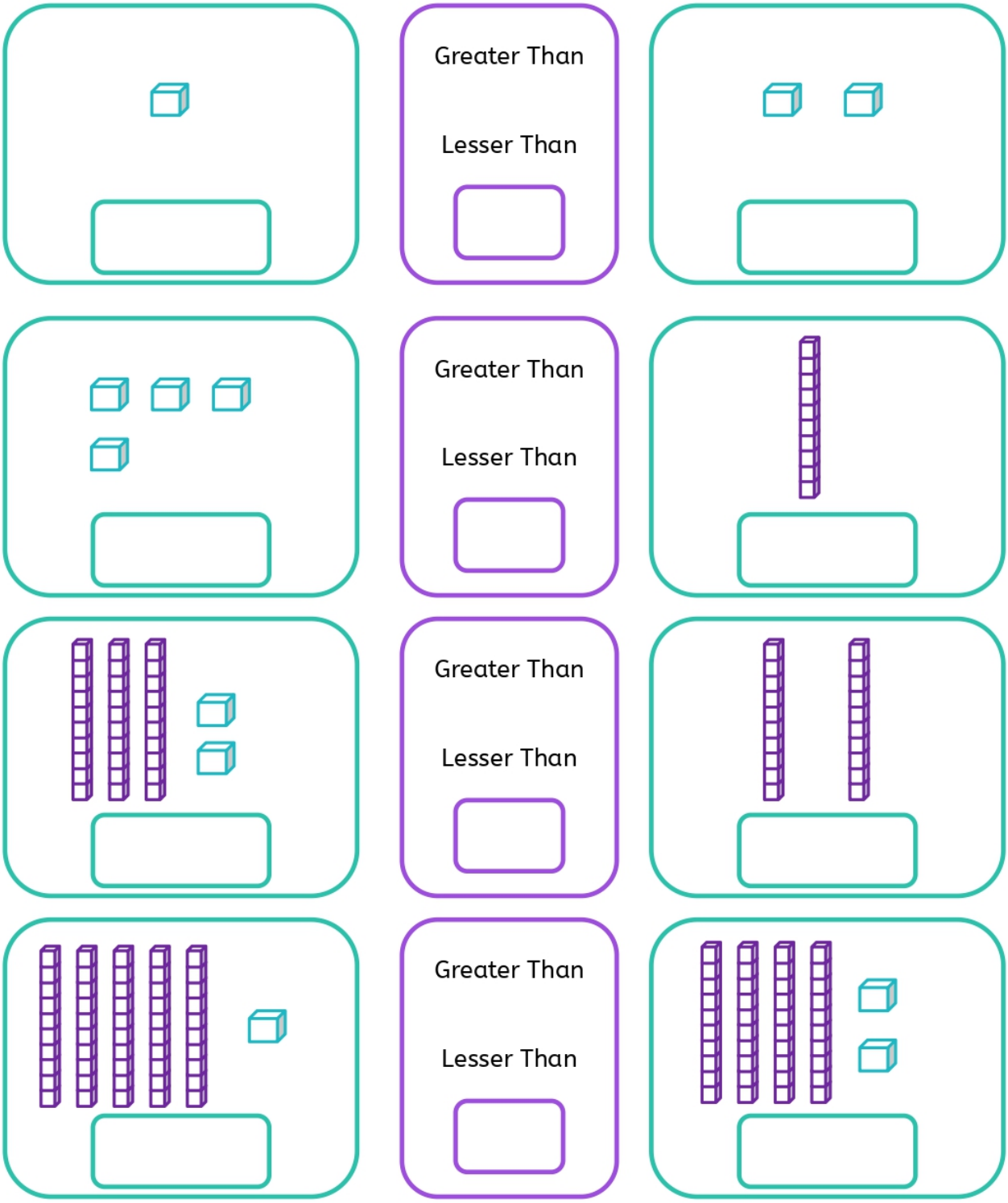

Compare and circle the correct greater-than or lesser-than keyword and write the symbol

Copyright © 2021 www.kikkibikki.com

Greater or Lesser

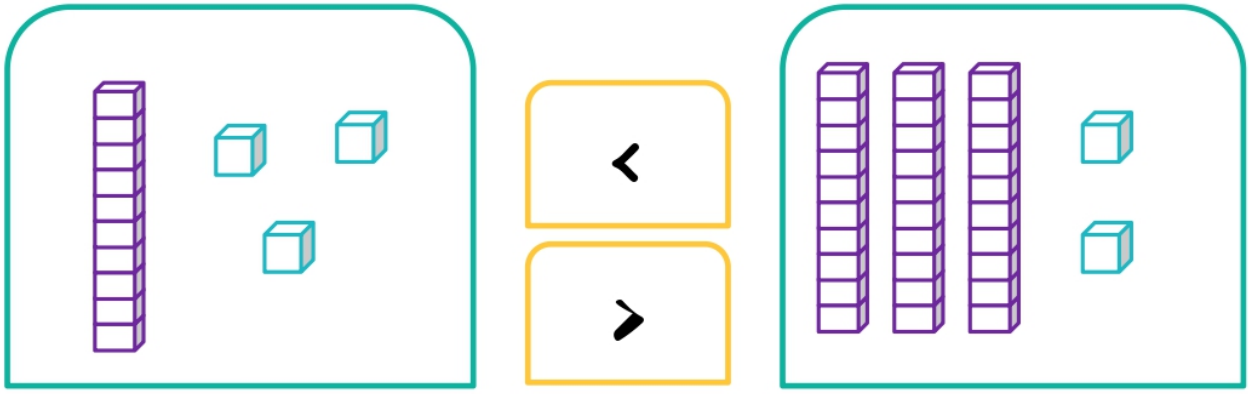

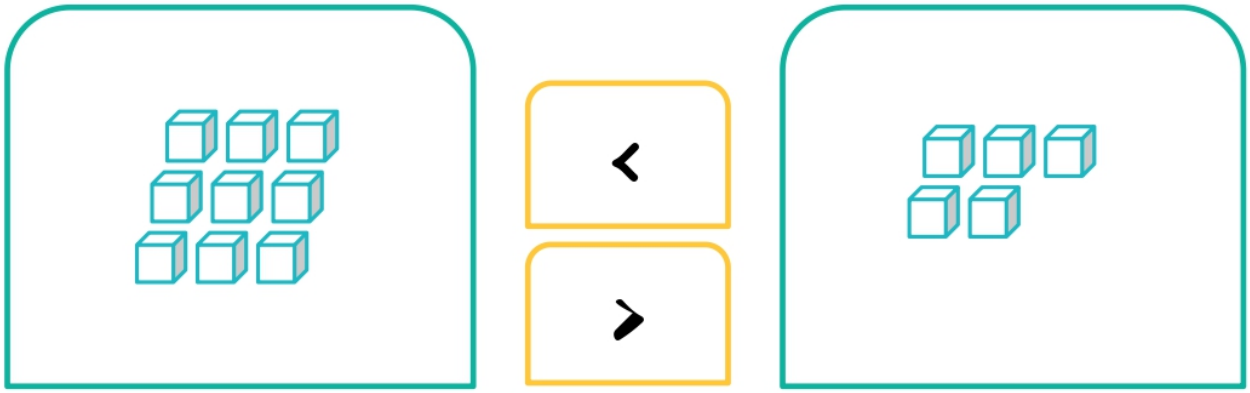

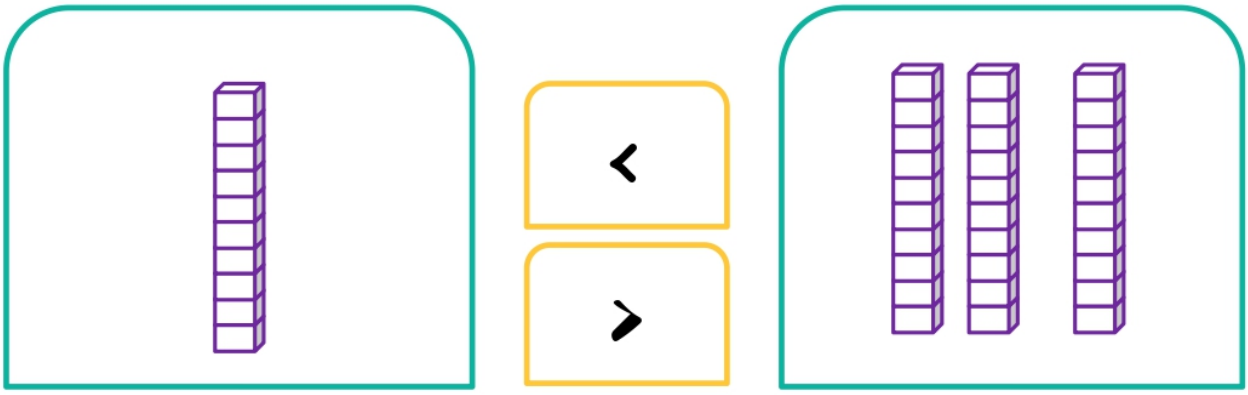

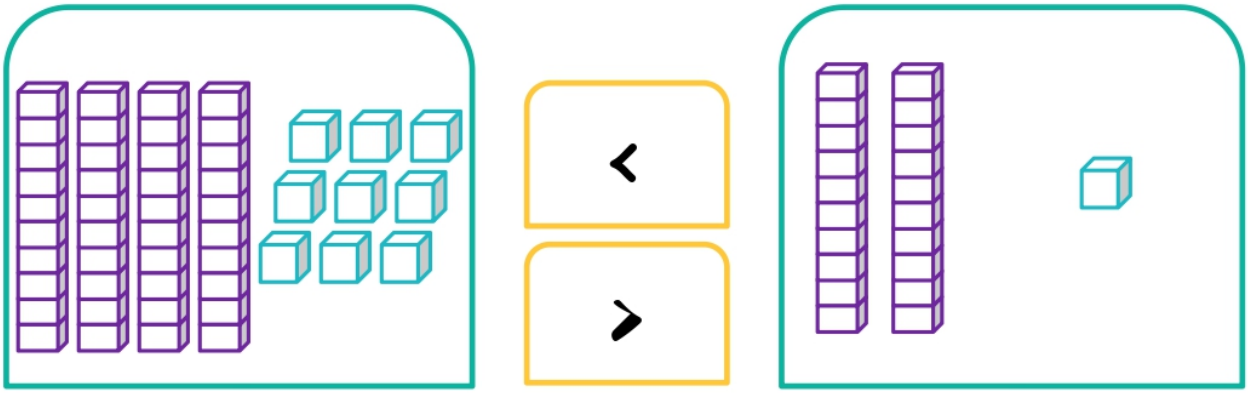

Color the right greater-than or lesser-than symbol

Copyright © 2021 www.kikkibikki.com

Greater or Lesser

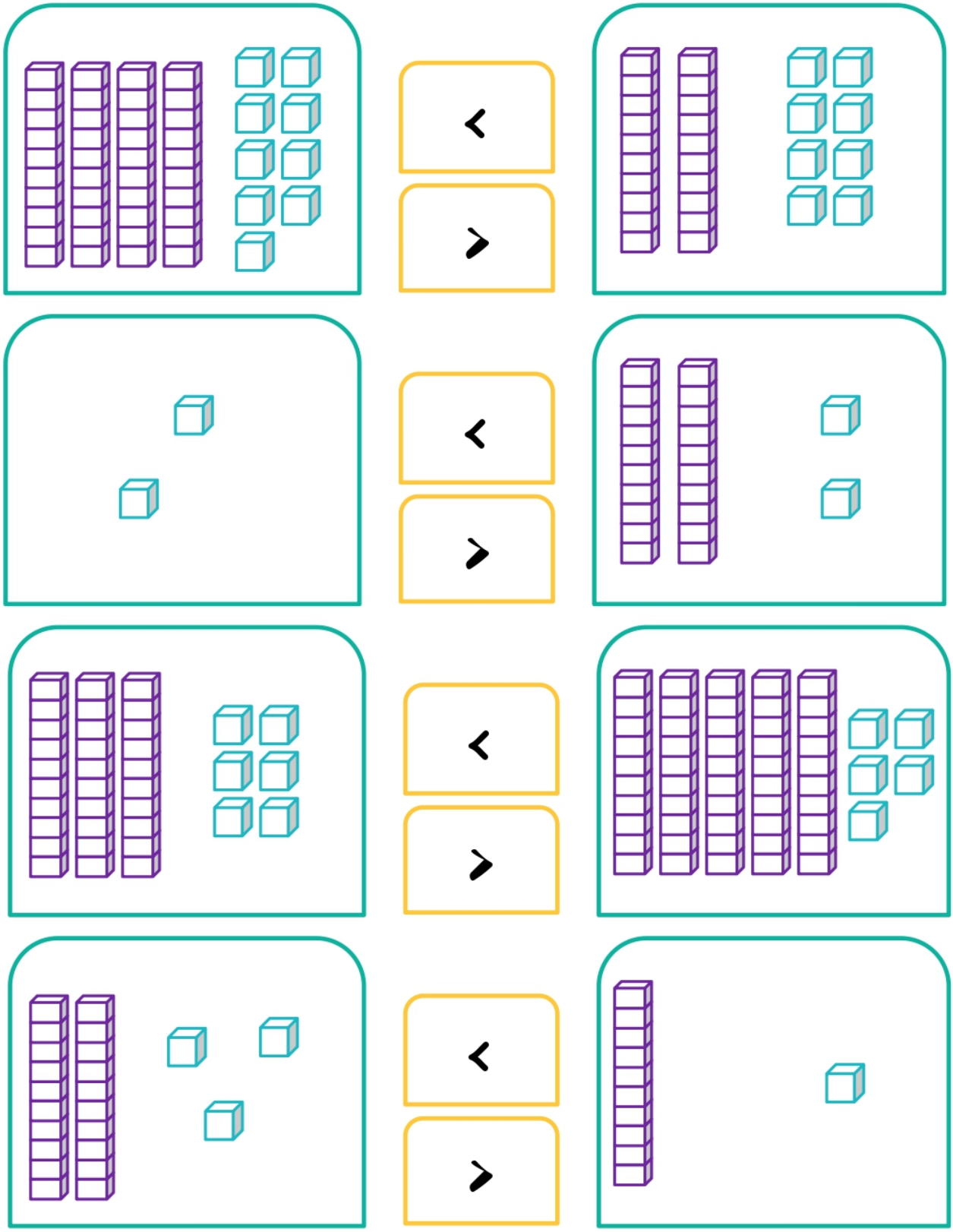

Color the right greater-than or lesser-than symbol

Copyright © 2021 www.kikkibikki.com

Greater or Lesser

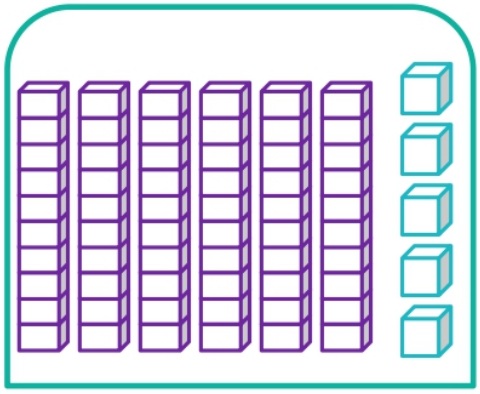

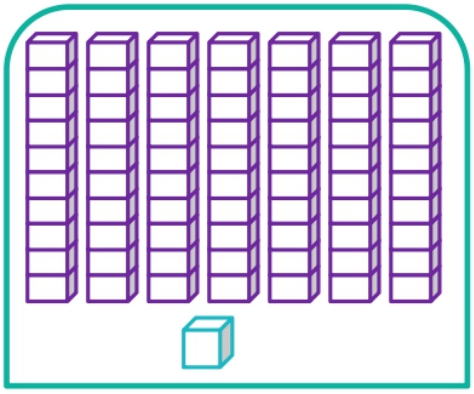

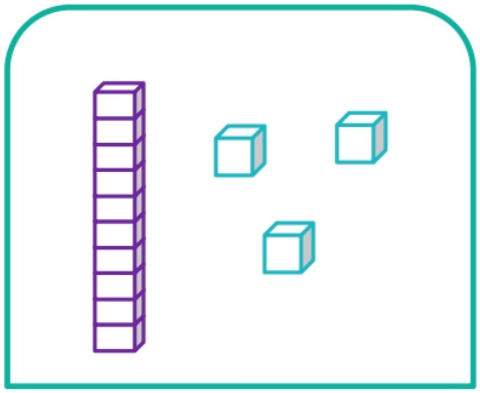

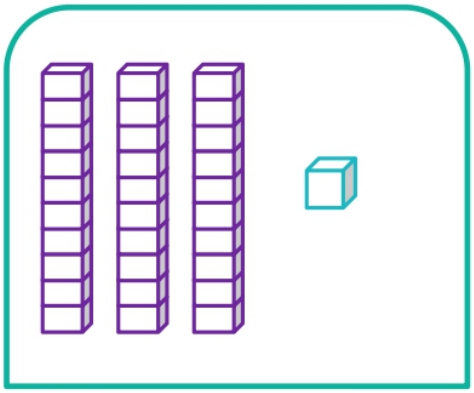

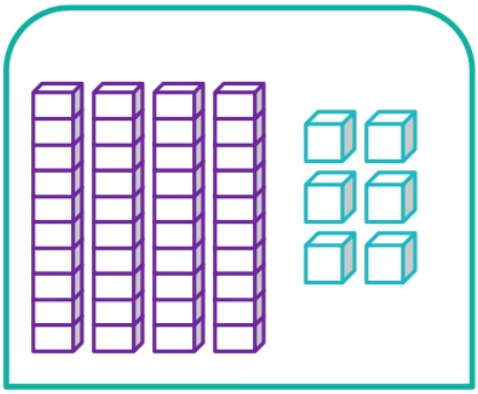

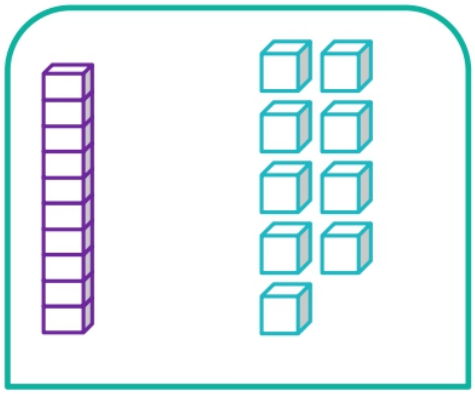

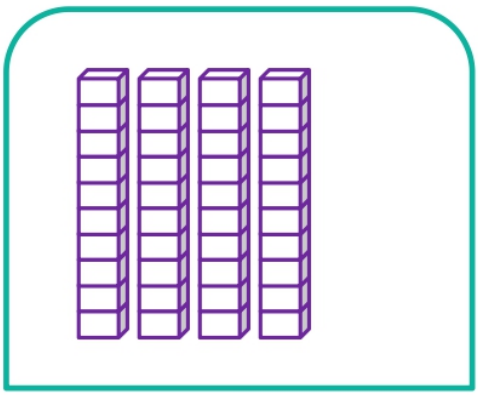

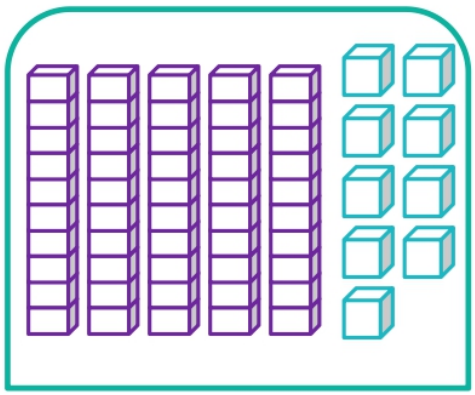

Color the right greater-than or lesser-than symbol

Copyright © 2021 www.kikkibikki.com

Greater or Lesser

Write the correct greater-than or lesser-than symbol

75 ◯

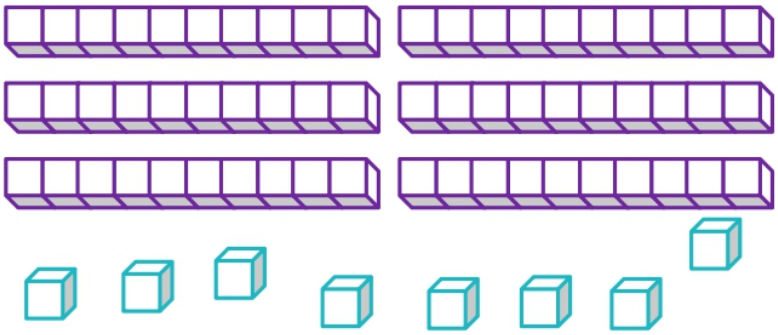

84 ◯

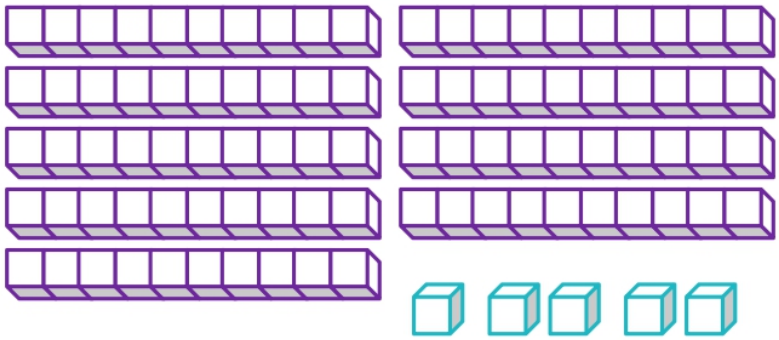

99 ◯

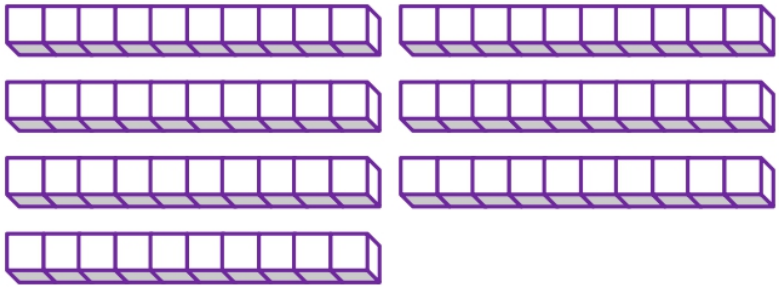

48 ◯

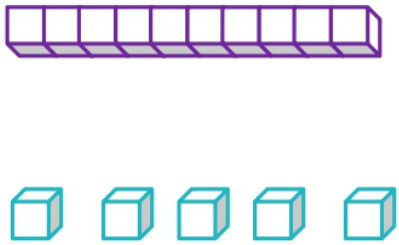

Copyright © 2021 www.kikkibikki.com

Greater or Lesser

Write the correct greater-than or lesser-than symbol

71 ◯

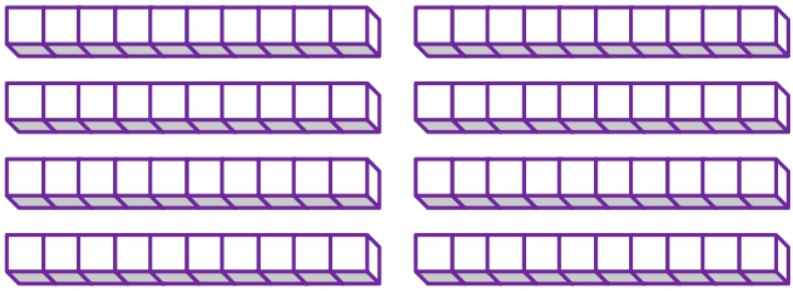

38 ◯

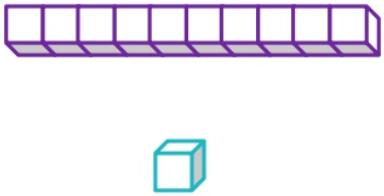

82 ◯

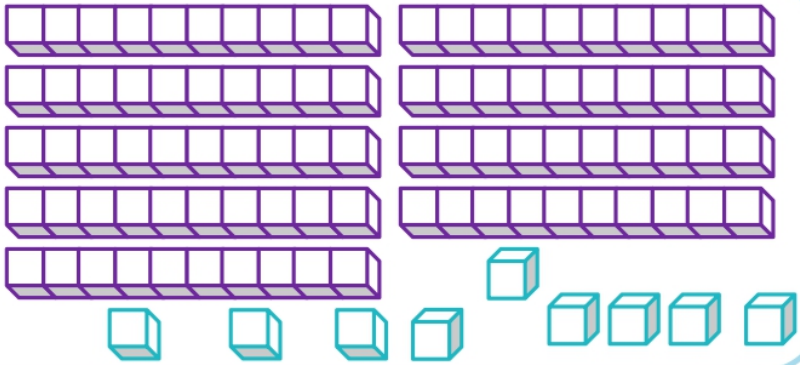

17 ◯

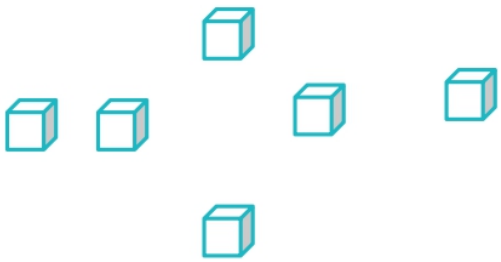

Copyright © 2021 www.kikkibikki.com

Greater or Lesser

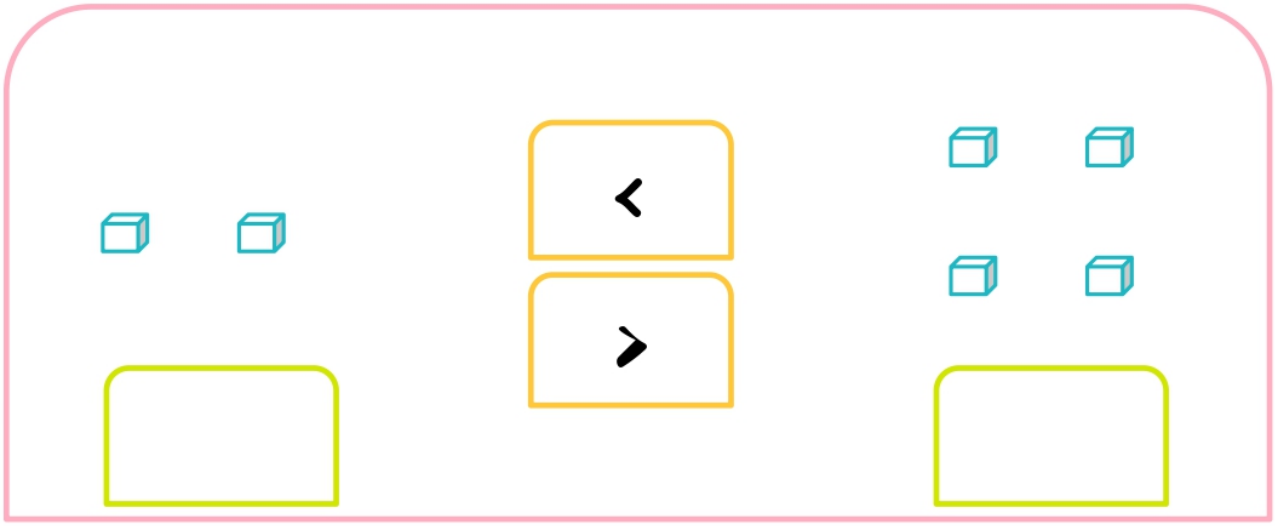

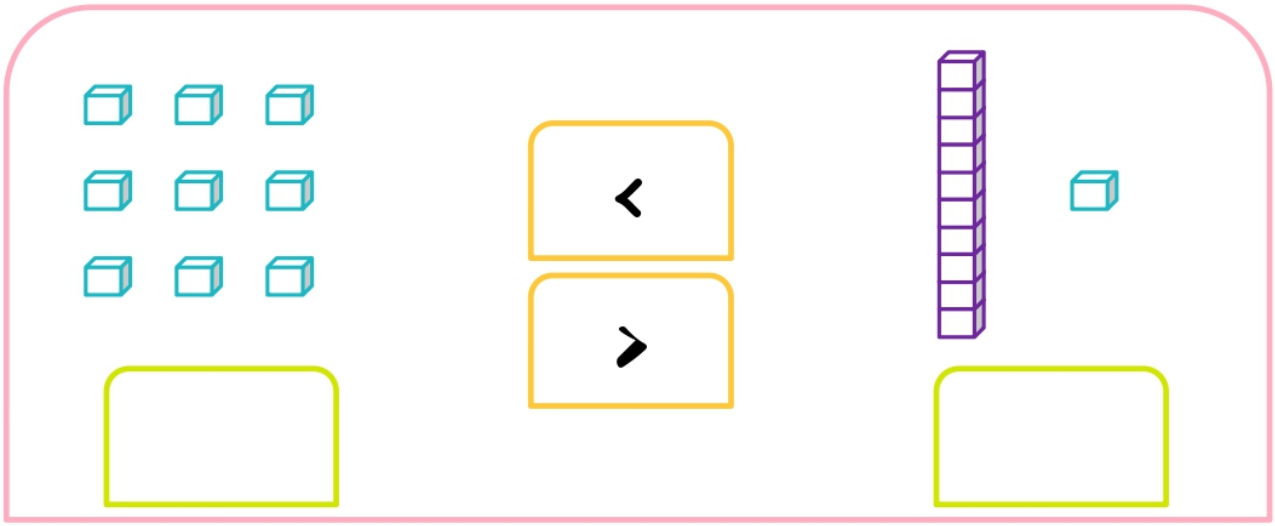

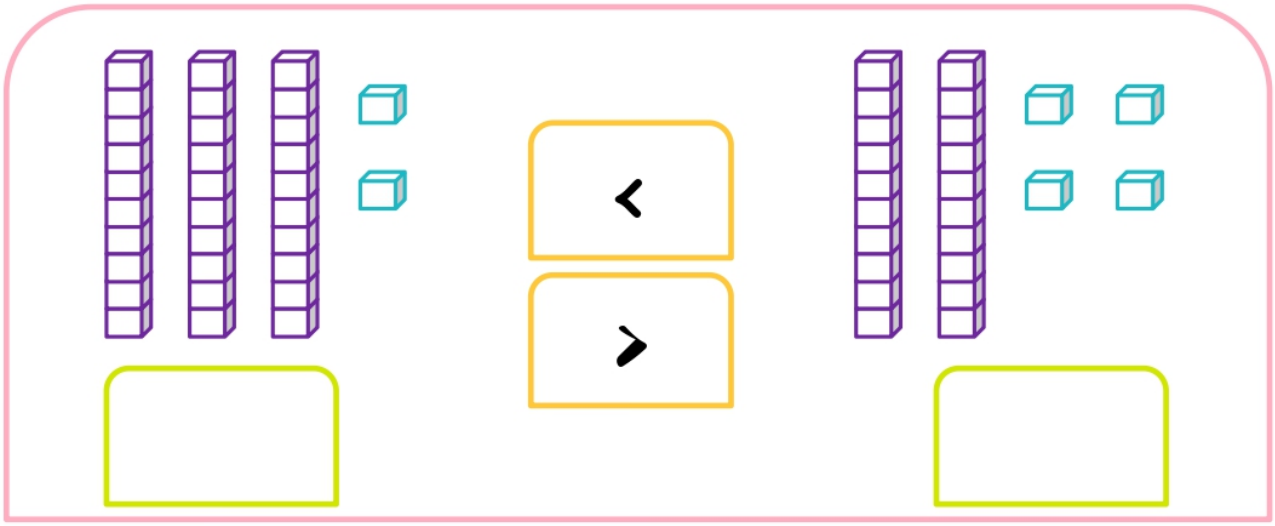

Write the number and color the right greater-than or lesser-than symbol

Copyright © 2021 www.kikkibikki.com

Greater or Lesser

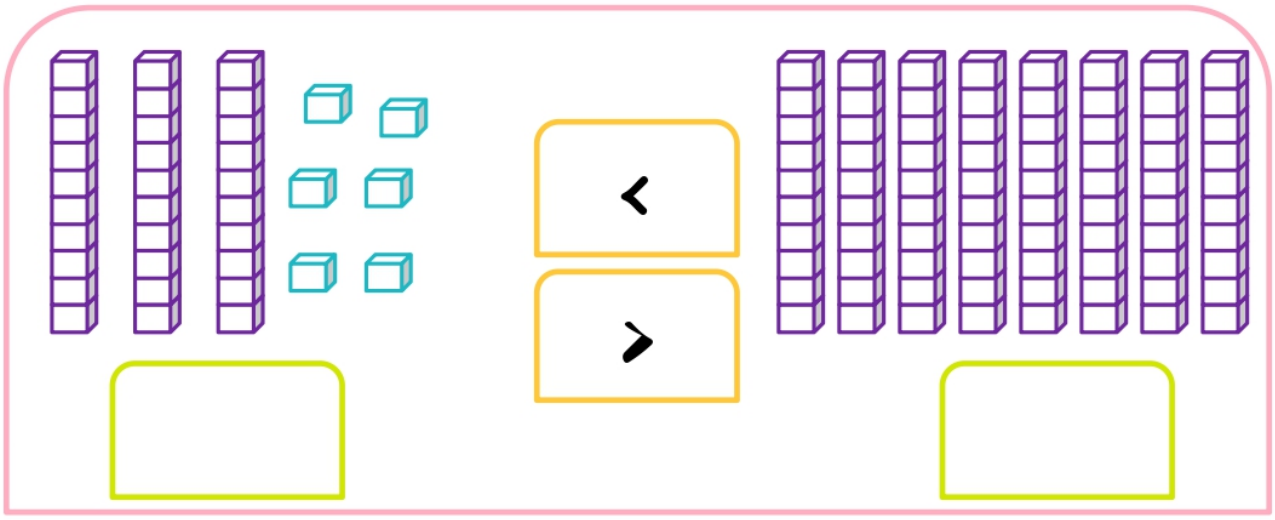

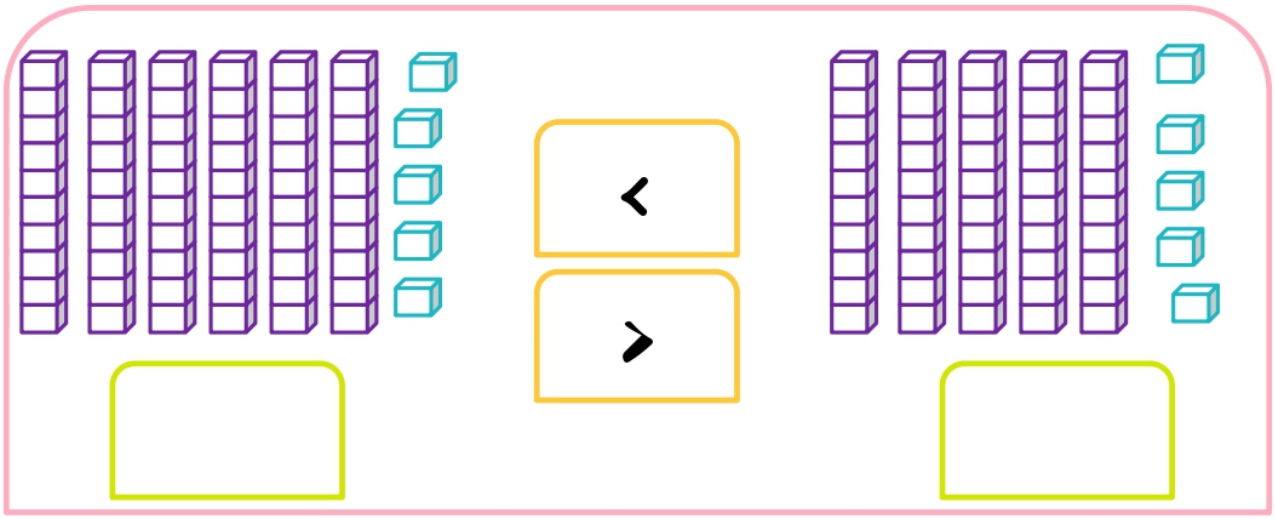

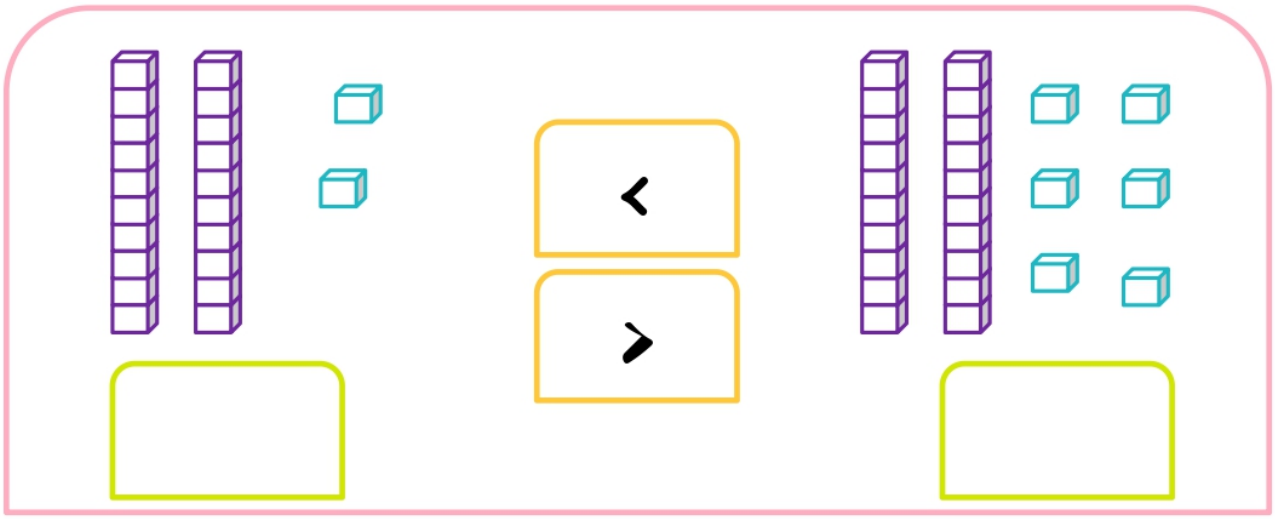

Write the number and color the right greater-than or lesser-than symbol

Copyright © 2021 www.kikkibikki.com

Greater or Lesser

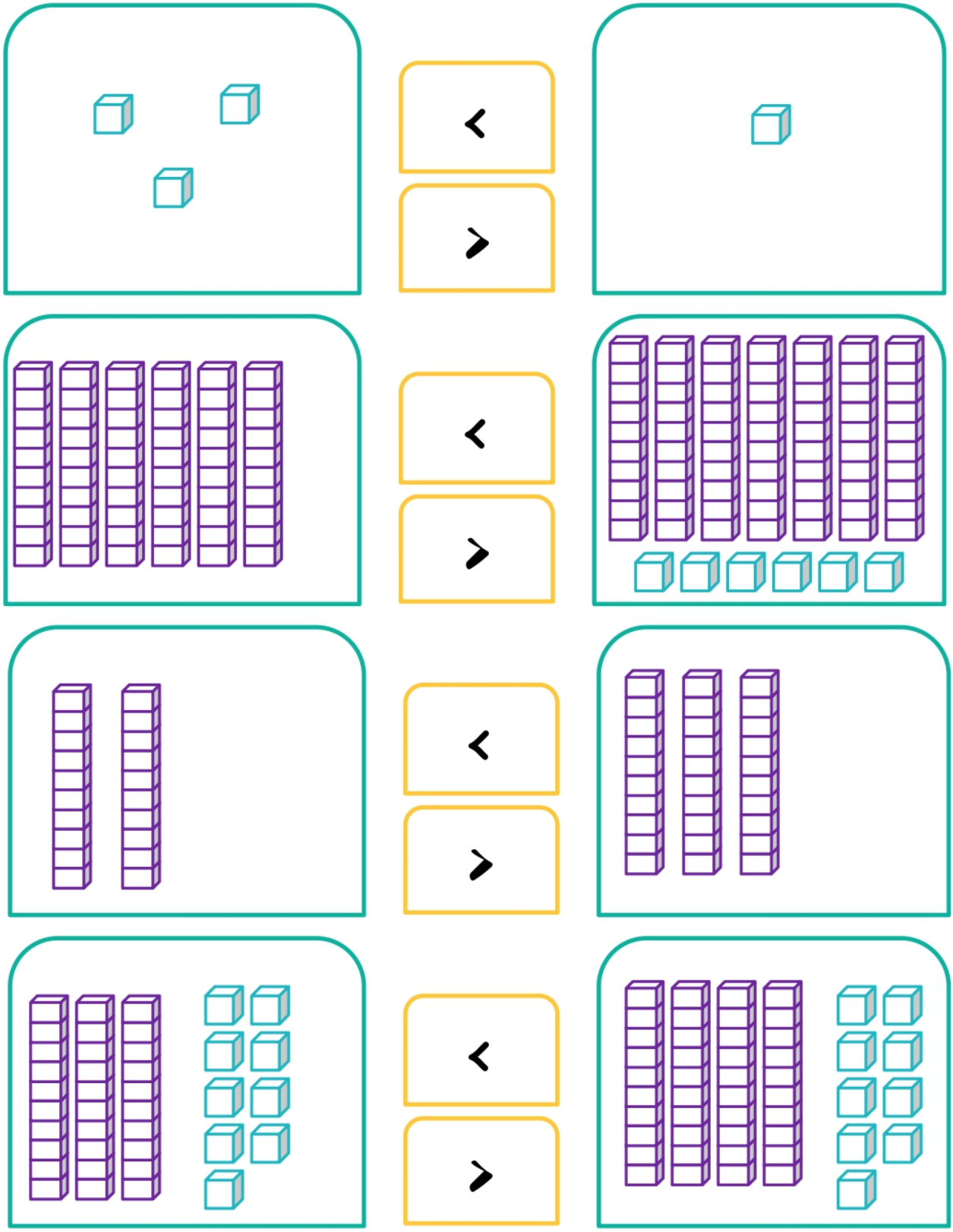

Color the right greater-than or lesser-than symbol

Copyright © 2021 www.kikkibikki.com

Greater or Lesser

Write the correct greater-than or lesser-than symbol

12 ◯

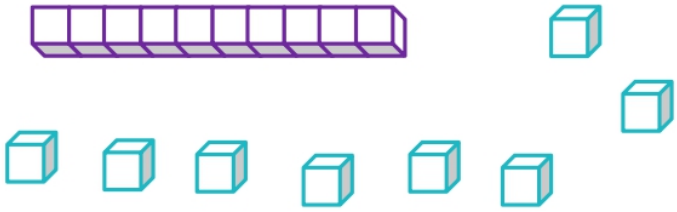

25 ◯

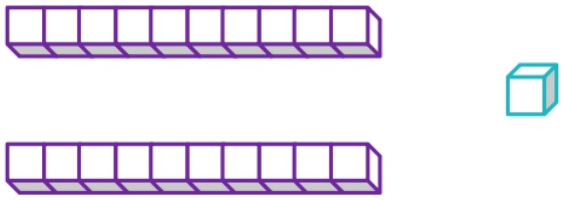

33 ◯

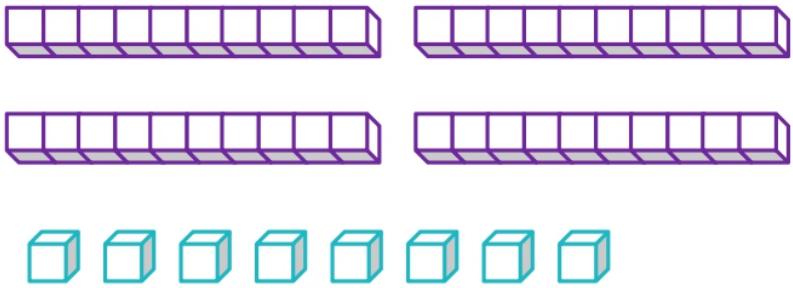

25 ◯

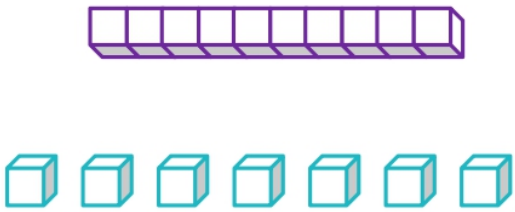

Copyright © 2021 www.kikkibikki.com

Greater or Lesser

Write the correct greater-than or lesser-than symbol

58 ◯

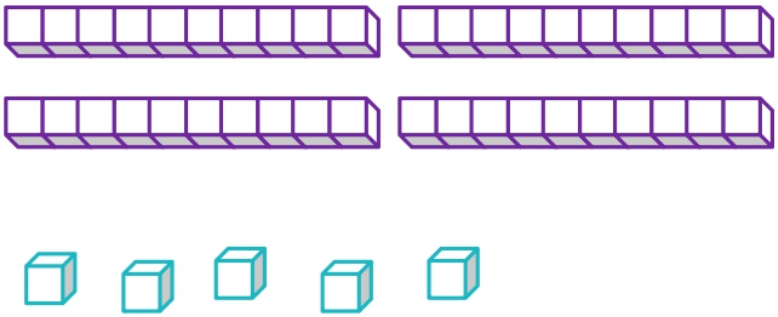

18 ◯

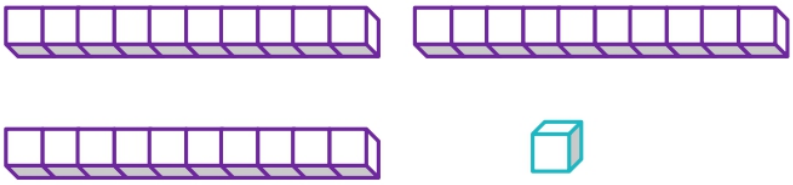

66 ◯

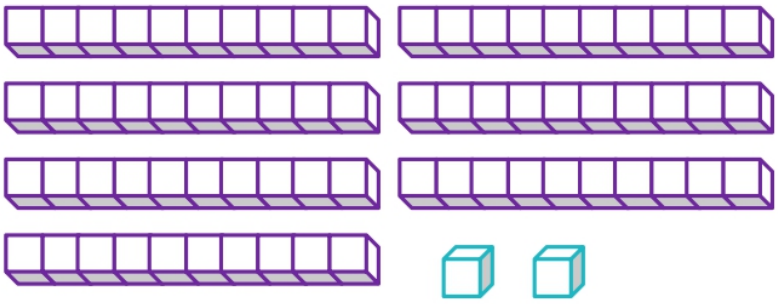

27 ◯

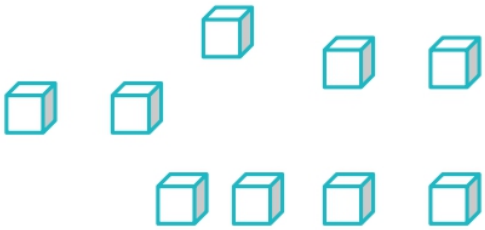

Copyright © 2021 www.kikkibikki.com

Greater or Lesser

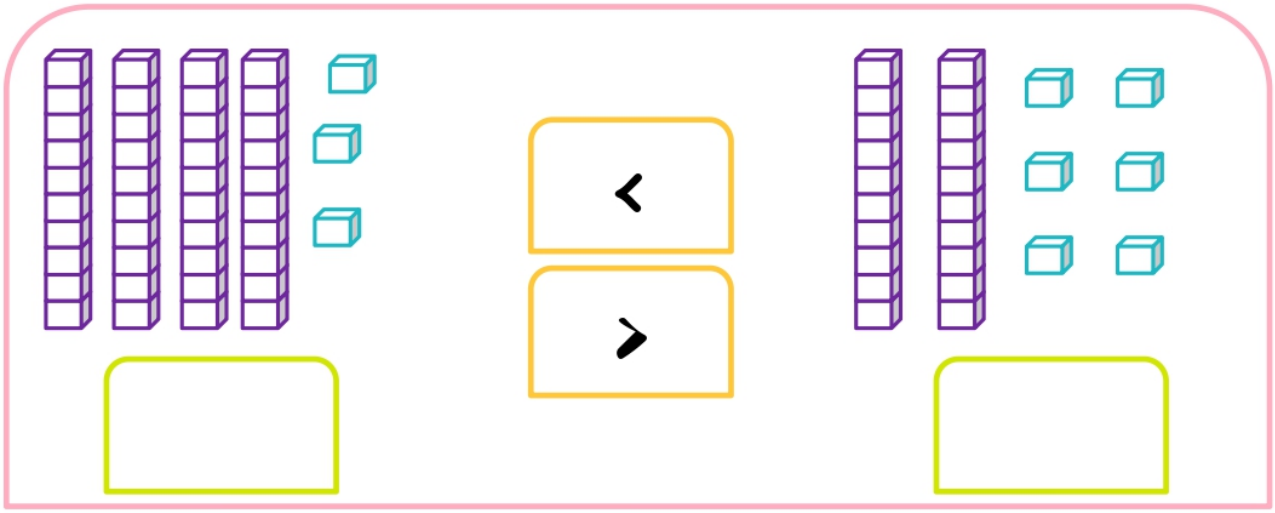

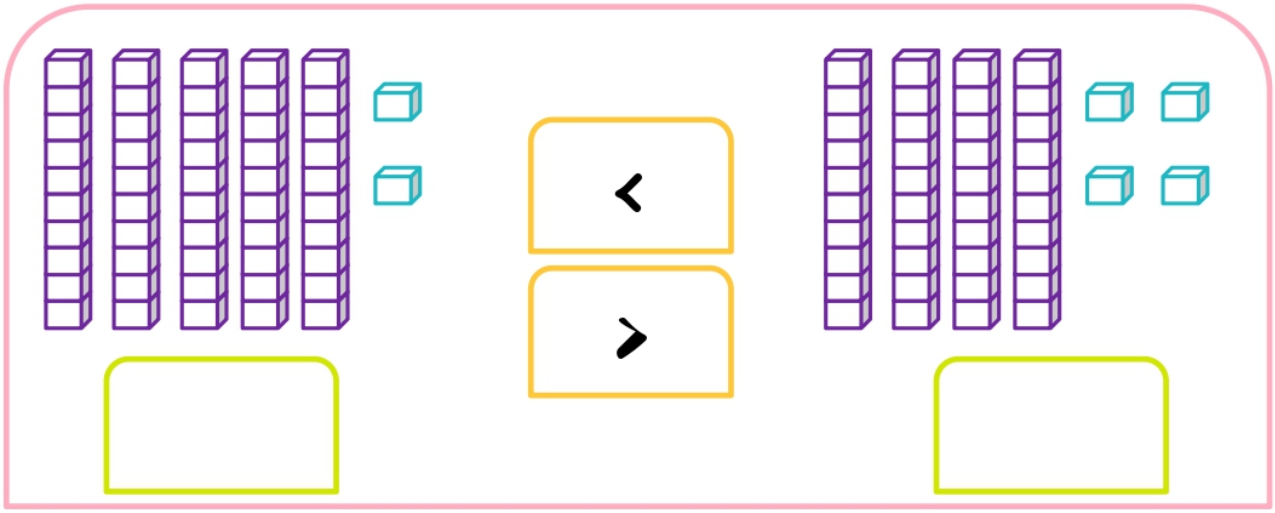

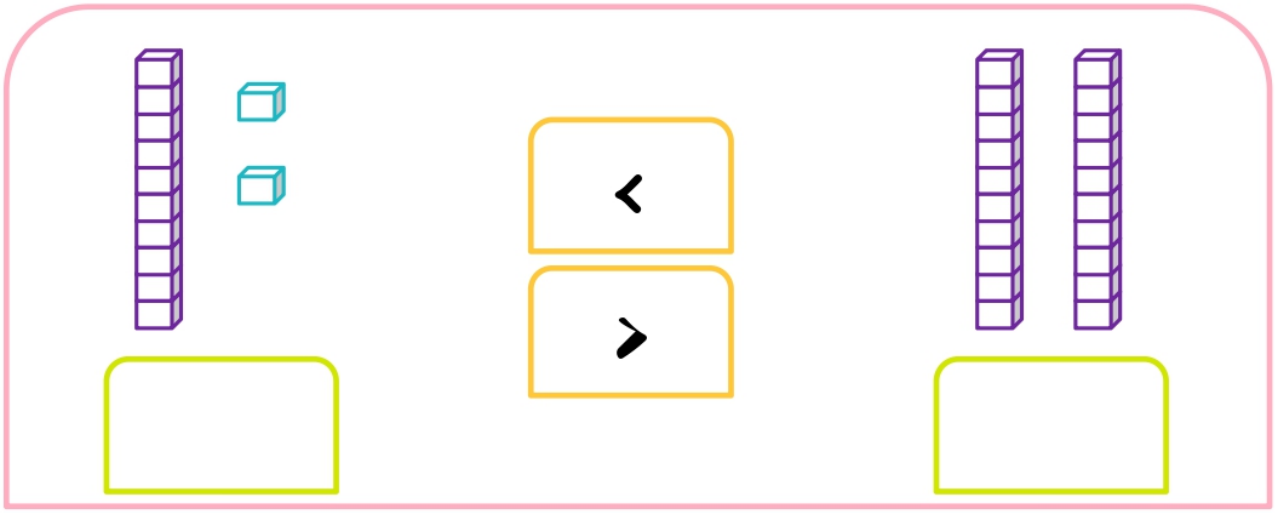

Write the number and color the right greater-than or lesser-than symbol

Copyright © 2021 www.kikkibikki.com

Greater or Lesser

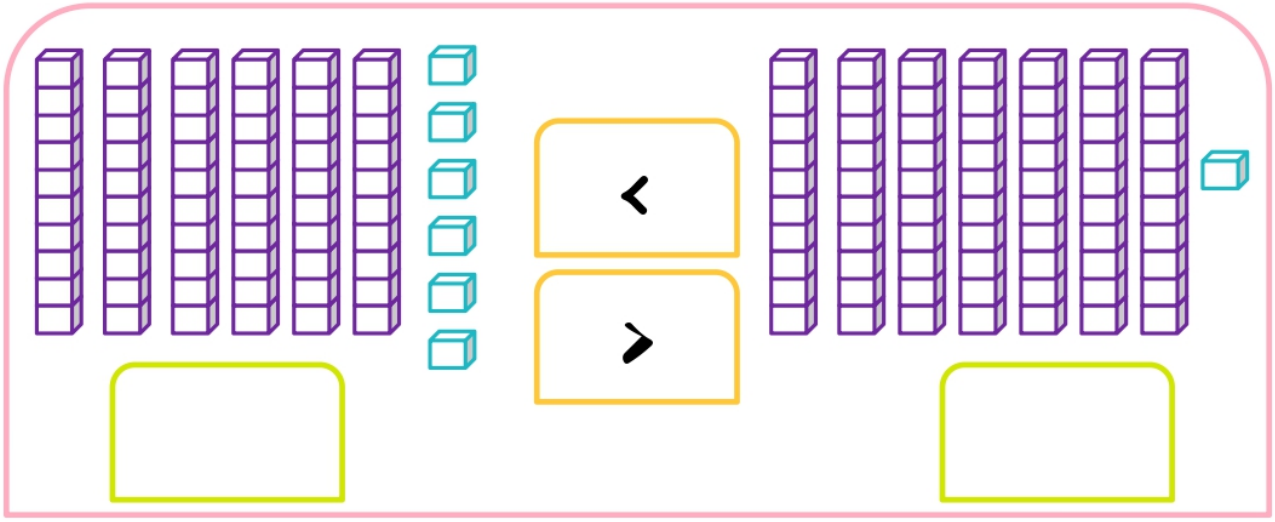

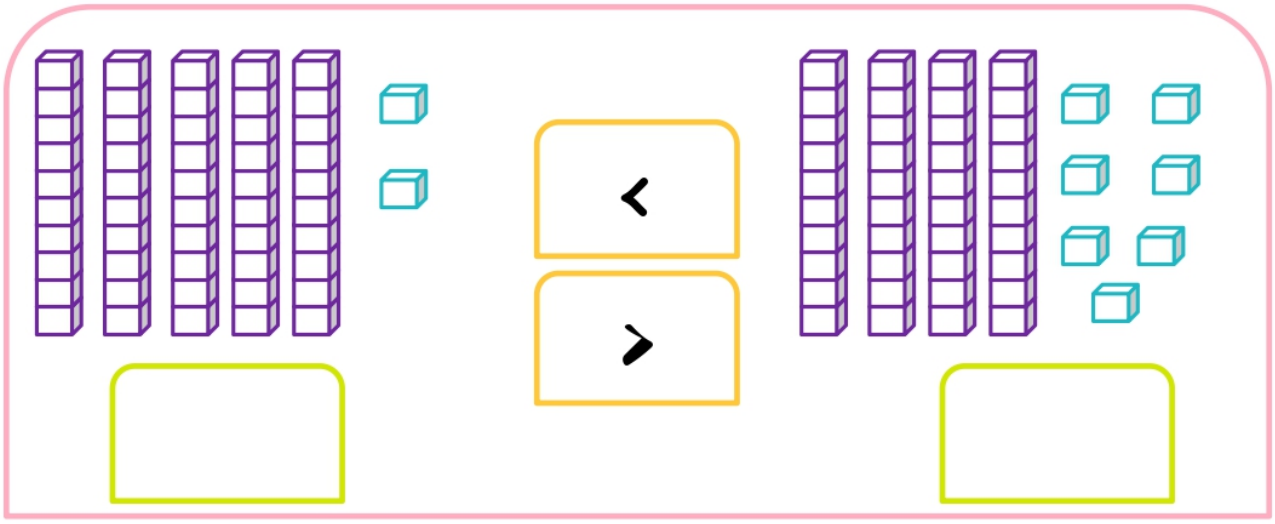

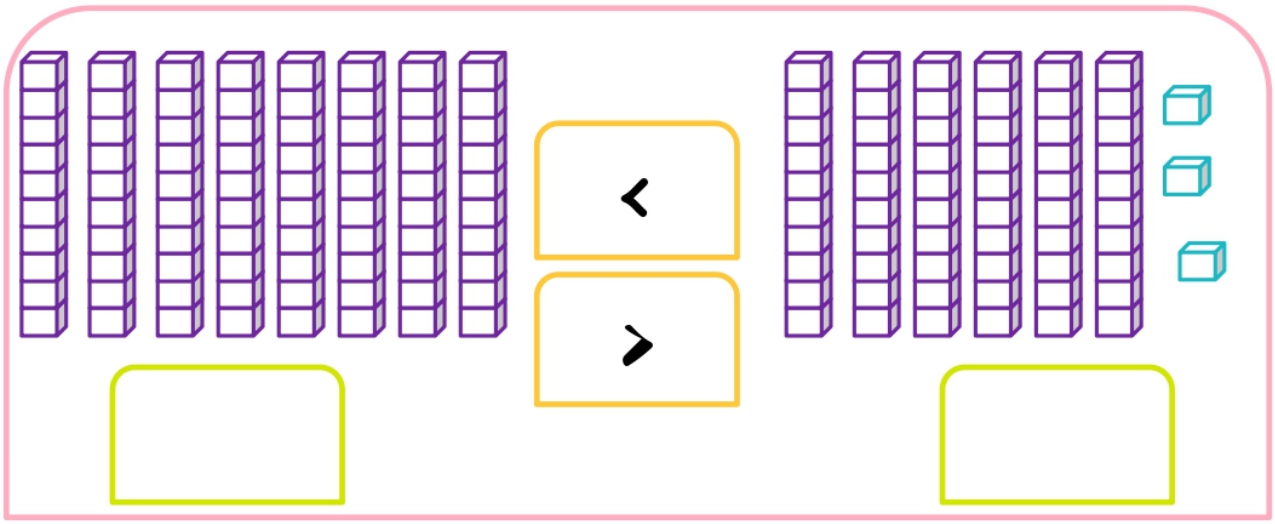

Write the number and color the right greater-than or lesser-than symbol

Copyright © 2021 www.kikkibikki.com

Quantity Discrimination

Compare and write the greater-than or lesser-than symbol

33	☐	17	28	☐	14
19	☐	20	66	☐	55
25	☐	13	42	☐	66
41	☐	32	52	☐	78
24	☐	18	16	☐	19
50	☐	33	47	☐	70
35	☐	44	36	☐	17

Copyright © 2021 www.kikkibikki.com

Quantity Discrimination

Compare and write the greater-than or lesser-than symbol

2	☐	3	7	☐	3
5	☐	3	9	☐	10
4	☐	8	11	☐	16
5	☐	3	12	☐	19
9	☐	6	8	☐	3
12	☐	17	15	☐	16
20	☐	13	3	☐	7

Copyright © 2021 www.kikkibikki.com

Quantity Discrimination

Compare and write the greater-than or lesser-than symbol

42		63	67		43
95		83	99		50
64		78	41		66
25		13	11		9
69		66	88		53
72		77	65		86
80		93	80		99

Copyright © 2021 www.kikkibikki.com

Quantity Discrimination

Compare and write the greater-than or lesser-than symbol

66	☐	17	74	☐	72
99	☐	20	41	☐	31
15	☐	3	22	☐	13
9	☐	12	81	☐	80
84	☐	88	96	☐	99
60	☐	43	57	☐	94
11	☐	14	65	☐	77

Copyright © 2021 www.kikkibikki.com